# Grade 1: Week 17 & 18 / Ntambondunge 1: Shivike 17 na 18

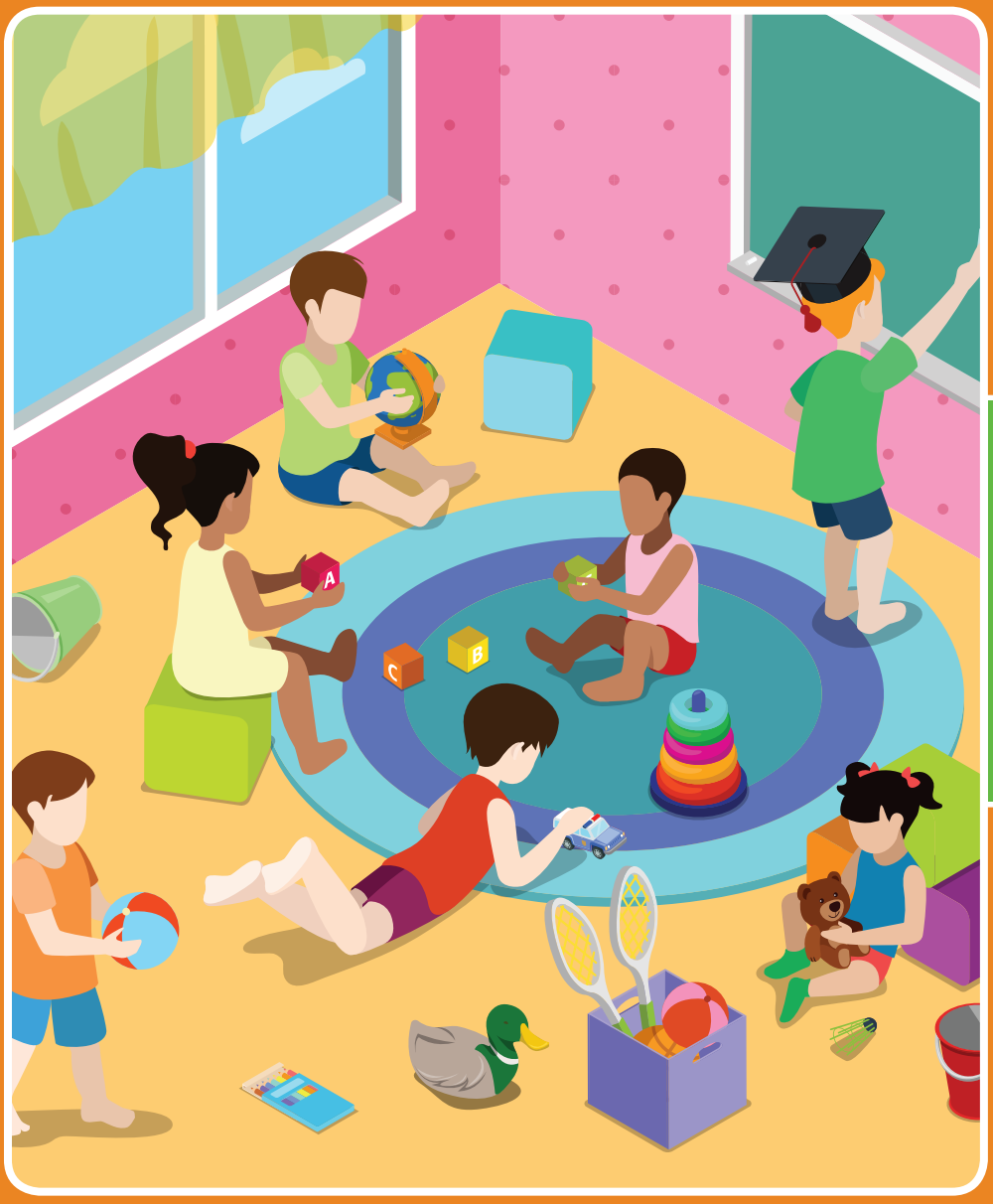

English / Rumanyo

# My friends & Being safe/ Vaholi vande naghukali nawa

Ministry of Education, Arts and Culture
NAMIBIAN COMMUNITY TRUST
Capricorn Foundation
unicef for every child
My Zone ONLINE SCHOOL

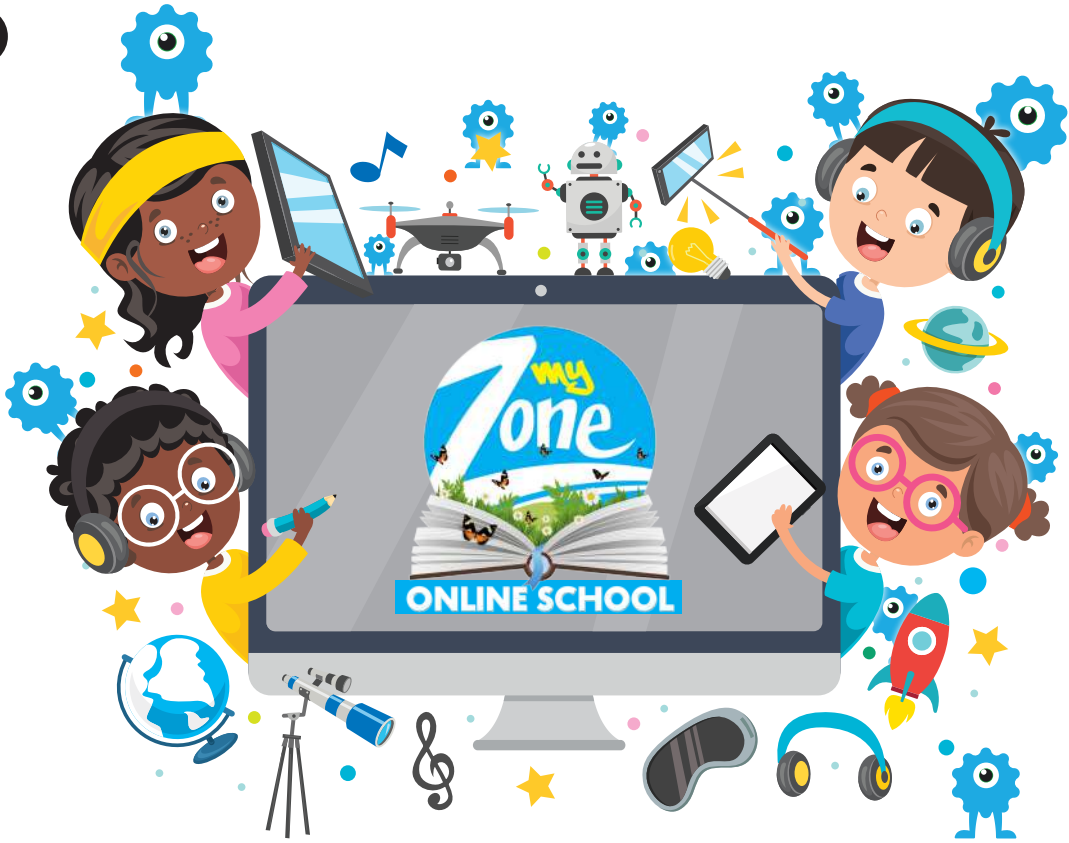


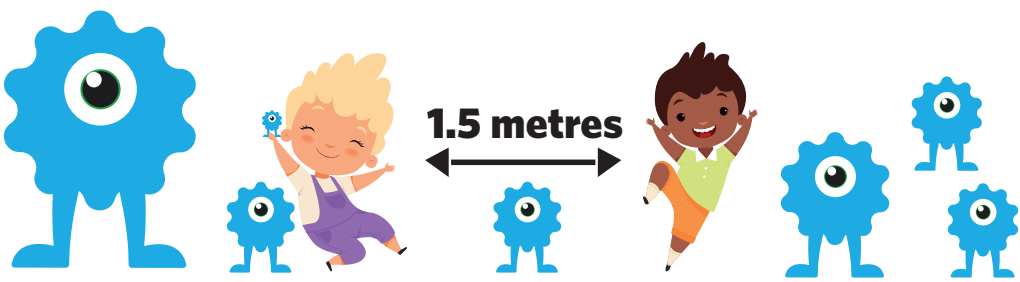


| 1 | 2 | 3 | 4 | 5 |
|---|---|---|---|---|

These numbers indicate which day you can complete each worksheet! But if you want to, you can work ahead and do the rest as well.

**This publication is a collaboration between the Ministry of Education, Arts and Culture and Namibia Media Holdings. This publication is sponsored by the Ministry.**

**Copyright © Ministry of Education, Arts and Culture.** All parts of this publication cannot be reproduced, stored in a retrieval system or transmitted in any form or by any means, electronic, mechanical, photocopying, recording or otherwise without prior permission of the Ministry of Education, Arts and Culture or the Publisher.

**Production by: Namibia Media Holdings** NMH NAMIBIA MEDIA HOLDINGS **Printing: Newsprint Namibia** newsprint NAMIBIA

**The Ministry of Education, Arts and Culture**
**www.moe.gov.na**

Shivike 17 | English/Rumanyo | 1

# Sight words / Nkangomonayiko

**Read:** no go can help

Trace it:

no no no

go go go

can can

help help

Write it:

**Varura:** hawe yenda kuvura kuvatera

Dekera:

hawe

yenda

kuvura

kuvatera

Tjanga:

Search the vocabulary words.

| | | | | |
|---|---|---|---|---|
| c | a | n | g | o |
| h | h | e | l | p |
| e | c | g | o | n |
| l | a | n | o | o |
| p | n | y | w | e |

Shana nkango monayiko mushimbangu.

| | | | | | | | |
|---|---|---|---|---|---|---|---|
| k | a | n | g | y | o | f | k |
| p | h | a | w | e | t | y | u |
| h | e | b | u | n | k | h | v |
| k | r | n | y | d | l | u | u |
| o | f | e | f | a | m | s | r |
| k | u | v | a | t | e | r | a |





**Copyright © Ministry of Education, Arts and Culture.**
All rights reserved. No part of this specific publication may be reproduced without prior permission.

1

# Sight words / Nkangomonayiko

**Read:** good bad caring friends

Trace it:

good
bad
caring
friends

Write it:

**Varura:** ghuwa ghudona kupakera mbiri vaholi

Dekera:

ghuwa
ghudona
kupakera mbiri
vaholi

Tjanga:

**Unscramble the letters:**

gincar dogo dba ndsfrie

_____ _____ _____ _____

**Tjanga nawa ndanda ghuruwane nkango.**

parakeku rimbi waghu doghuna hovali

_____ _____ _____ _____





**Copyright © Ministry of Education, Arts and Culture.**
All rights reserved. No part of this specific publication may be reproduced without prior permission.

# Number 17 / Nomora 17

1

Colour in / Kwita ndombwe

17

Make 17 dots on the dice / Ruwana vindomo 17 muvimbangu

Clircle the word seventeen / Dingilika nkango ronantambiri

seventeen/ronantambiri

sixteen/ronantayimwe

fifteen/ronatano

Trace / Dekera

17 17 17

ronantambiri

Write / Tjanga

Colour in 17 triangles / Kwita ndimbwe vikovhutatu 17

Colour in 17 blocks / Kwita ndombwe vimbangu 17

Colour in the number 17 / Kwitandombwe nomora 17

| | | | | |
|---|---|---|---|---|
| 15 | 12 | 16 | 7 | 17 |
| 17 | | 17 | | 15 |

Before and after 17 / Kuruku nakumeho

| | | |
|---|---|---|
| | 17 | |

Shivike 17

Ntambundunge 1

Ministry of Education, Arts and Culture

Capricorn Foundation

**Copyright © Ministry of Education, Arts and Culture.**
All rights reserved. No part of this specific publication may be reproduced without prior permission.

My Zone ONLINE SCHOOL

# English Activity

2

## Phonics

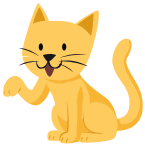

Replace beginning sounds to form new words:

cat

..... at

..... at

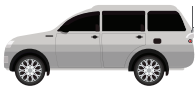

van

..... an

..... an

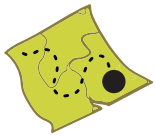

map

..... ap

..... ap

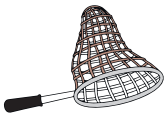

net

..... et

..... et

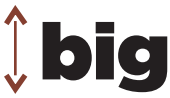


big

..... ig

..... ig

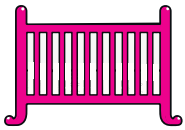

cot

..... ot

..... ot

Shivike 17

Ntambundunge 1



**Copyright © Ministry of Education, Arts and Culture.**
All rights reserved. No part of this specific publication may be reproduced without prior permission.

2

# Number bonds / Lituro kumwe lyanomora

Use the number line to help you solve the number bonds. /
Ruwanita mutunda wanomora ghukuvatere mukukoshonona lituro kumwe lyanomora.

0 1 2 3 4 5 6 7 8 9 10 11 12 13 14 15 16 17 18 19 20

| | | | |
|---|---|---|---|
| 15 → 6, ☐ | 17 → ☐, 6 | 11 → 3, ☐ | 18 → ☐, 12 |
| ☐ → 17, 3 | 14 → 10, ☐ | ☐ → 9, 8 | 12 → ☐, 5 |
| 12 → 4, ☐ | 19 → ☐, 7 | 20 → ☐, 11 | 13 → 6, ☐ |
| 16 → 12, ☐ | 18 → 5, ☐ | 12 → ☐, 1 | 10 → ☐, 5 |
| 11 → 2, ☐ | 15 → ☐, 4 | 17 → 12, ☐ | 19 → ☐, 15 |





**Copyright © Ministry of Education, Arts and Culture.**
All rights reserved. No part of this specific publication may be reproduced without prior permission.

2

# Problem Solving / kumaghura maghudito

1.

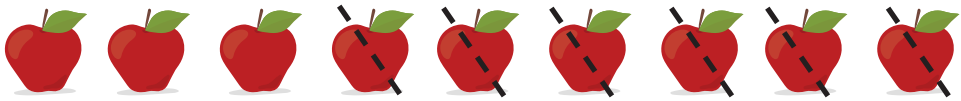

I have 9 appels. I eat 6 apples. How many apples are left?/ Ame kuna kara naapura 9. Ame mbyo nali po apura 6. Apura ngashi dina hupopo?

___ - ___ = ___

2.

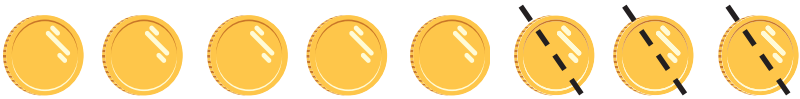

Sally has 8c. Tyger has 3c. What is the difference/ Shihako ana kara na 8c. Pera ana kara na 3c. Navingashi vinakushuvu vimaliva vyavo?

___ - ___ = ___

3.

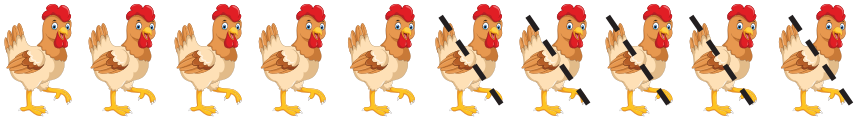

There are 10 chickens. 5 chicken ran away. How many chickens are left?/ Kuna kara nkuku 10. Nkuku 5 dina duka po. Nkuku ngashi dina hupopo?

___ - ___ = ___

4.

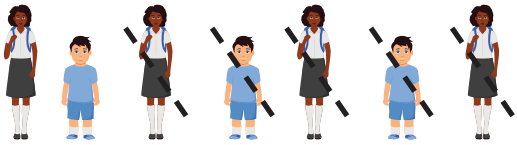

I see 7 people. 5 people walked away. How many people are left?/ Ame kuna kumona vantu 7. Vantu 5 vana tundu po. Vantu vangashi vana hupopo?

___ - ___ = ___





**Copyright © Ministry of Education, Arts and Culture.**
All rights reserved. No part of this specific publication may be reproduced without prior permission.

# English Activity

2

## Revise Phonics

Sounds: b,c,m, d,e,f,t,g,h.

Fill in the beginning sound of the word:

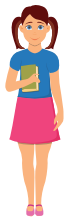

.....

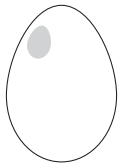

.....

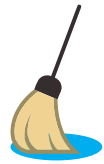

.....

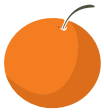

.....

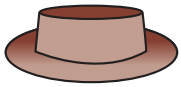

.....

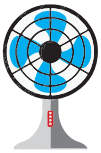

.....

Fill in the last sound of the word:

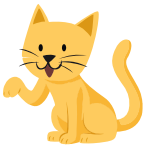

.....

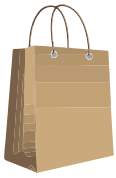

.....

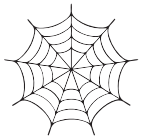

.....

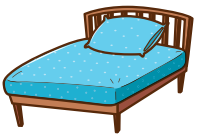

.....

Shivike 17

Ntambundunge 1



**Copyright © Ministry of Education, Arts and Culture.**
All rights reserved. No part of this specific publication may be reproduced without prior permission.

3

# Syllables / Dimushagharo

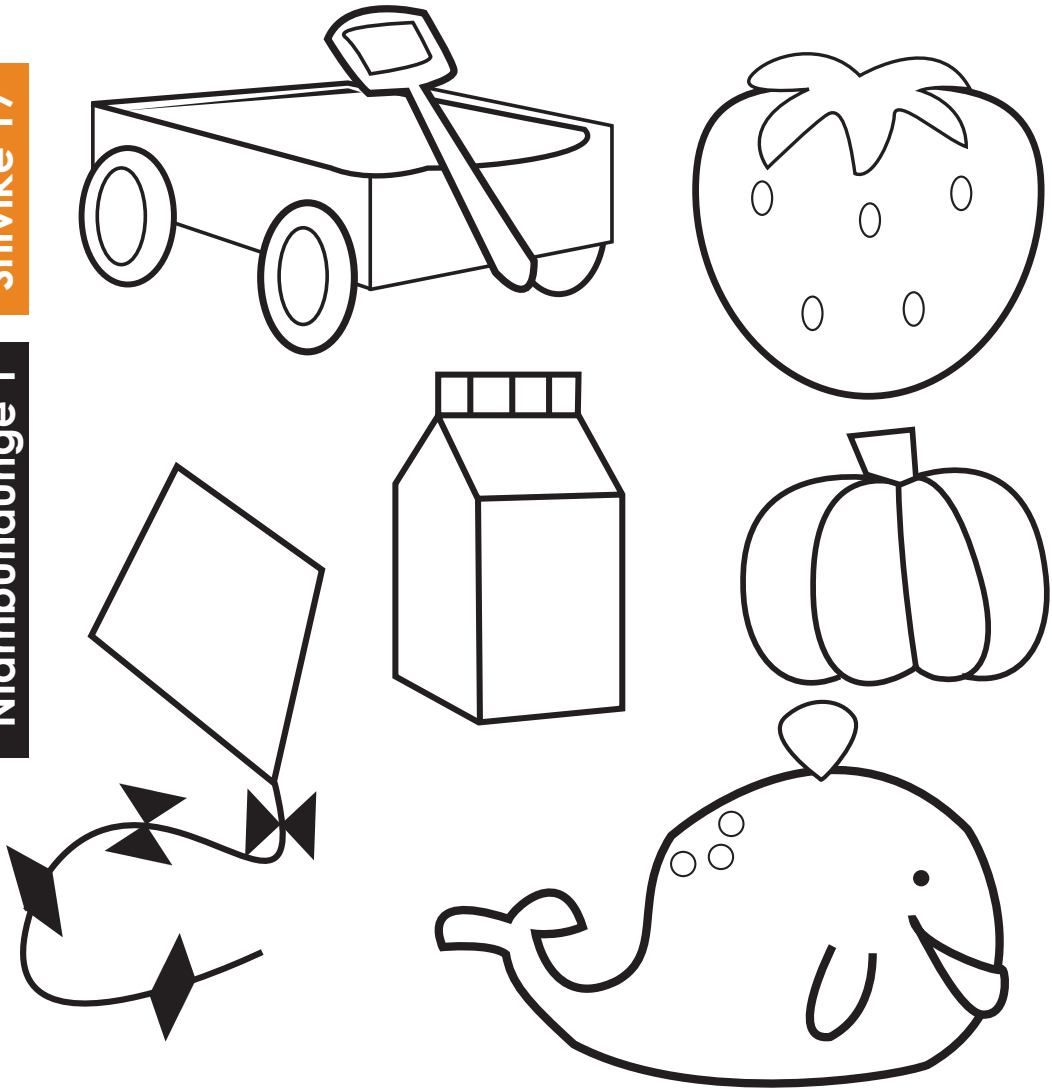

Clap the syllables. Use the code to colour the pictures. / Kanda dimushagharo. Ruwanita vikwitito kuntji ghukwite mafano kutwara kudimushagharo.

1 clap/kukanda 1

2 clap/kukanda 2

3 claps/kukanda 3

3 claps/kukanda 3

**Copyright © Ministry of Education, Arts and Culture.**
All rights reserved. No part of this specific publication may be reproduced without prior permission.

3

# Data Handling / Garafika

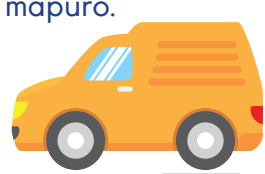

How do you get to school? / Weni wayendanga kushure?

Use the bar graph to answer the questions. /
Ruwanita garafika yavimbangu ghulimburure mapuro.

## Getting to school / Kuyenda kushure

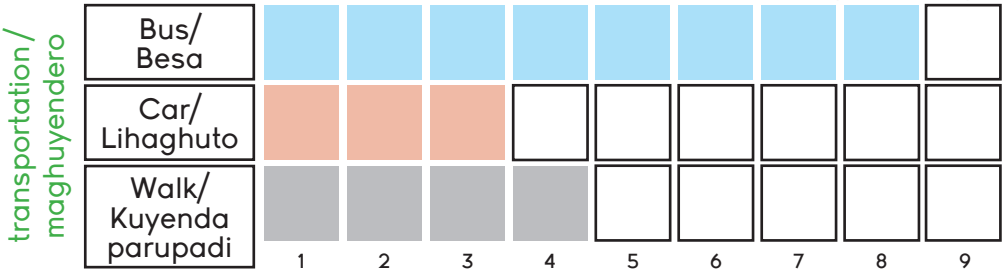


Number of children / Nomora yavanuke

1. How many children take the bus to school? / Vanuke vangashi vayendango nabesa? .....

2. How many children walk to school? / Vanuke vangashi vayendango parupadi kushure? .....

3. How many more children take the bus than a car? / Ghungi wavanuke vangashi vayendango nabesa kushure kupitakana nalihaghuto? .....

4. How many children take the bus and drive in a car in total? / Vanuke vangashi vayendango nabesa nalihaghuto kushure navantje kumwe? .....

5. Which transportation method do children take the most? / Ghuyendero munke vayenderanga shingi shavanuke? .....

6. Which transportation method do children take the least? / Ghuyendero munke vayenderanga vanuke vavasheshu? .....





**Copyright © Ministry of Education, Arts and Culture.**
All rights reserved. No part of this specific publication may be reproduced without prior permission.

4

# Vishwishongofanikito: vishwi vyaviviri 2D

| | Manita | Faneka nakukwita ndombwe |
|---|---|---|
| 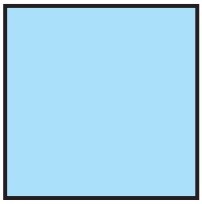 | Shishwi sha 2D oshino ne _____. Shasho kwakara nahuke. _____ Shasho kwakara navikondo. _____ | |
| 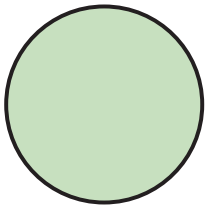 | Shishwi sha 2D oshino ne _____. Shasho kwakara nahuke. _____ Shasho kwakara navikondo. _____ | |
| 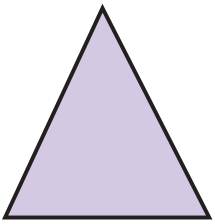 | Shishwi sha 2D oshino ne _____. Shasho kwakara nahuke. _____ Shasho kwakara navikondo. _____ | |
| 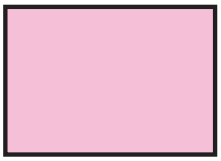 | Shishwi sha 2D oshino ne _____. Shasho kwakara nahuke. _____ Shasho kwakara navikondo. _____ | |



Ministry of Education, Arts and Culture

NAMIBIAN COMMUNITY TRUST

**Copyright © Ministry of Education, Arts and Culture.**
All rights reserved. No part of this specific publication may be reproduced without prior permission.

ONLINE SCHOOL

# Length / Unaure

Use your hand spans to measure the following: /
Ruwanita nyara ghumete ovino vina kukwamoko:

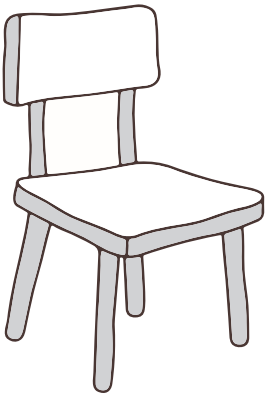

table / ntishe -

.....

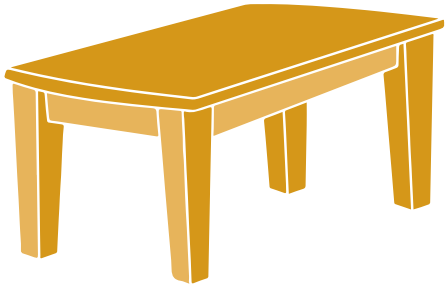

chair / shipuna -

.....

book / mbapira -

.....

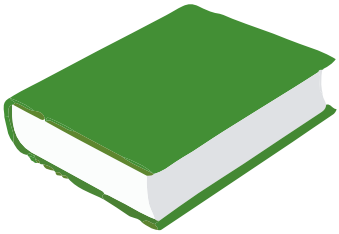

Use your footsteps to measure the following: /
Ruwanita mpadi ghumete ovino vina kukwamoko:

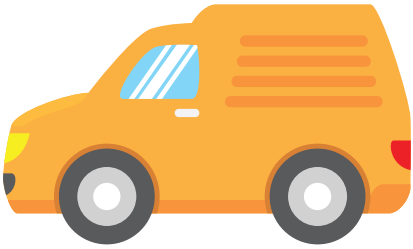

car / lihaghuto -

.....

one side of your room /
ruha rumwe rwandjugho yoye-

.....

gate / heka -

.....



Ministry of Education, Arts and Culture

Capricorn Foundation

**Copyright © Ministry of Education, Arts and Culture.**
All rights reserved. No part of this specific publication may be reproduced without prior permission.

My Zone ONLINE SCHOOL

4

# Reading comprehension/ Kuvarura nalikwatoghano

Read the short passage and answer the questions.



My Friend
My friend's name is Ben. Ben is a great friend. He is five years old. Ben plays soccer. We have so much fun together!

1. What is my friend's name?

_____

2. How old is he?

_____

3.

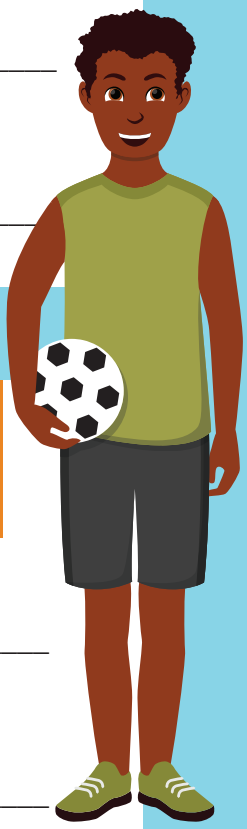

What does he play?

_____

Varura shitimwitira shashifupi nakulimburura mapuro:

Muholi wande
Lidina lyamuholi wande ne Tame. Tame muholi wa-muwa shiri. Ghuye mwaka dendi 5. Tame kudana bara yakutanga. Atwe kudanaghuka kumwe!

1. Are lidina lyamuholi wande?

_____

2. Ngashi mwaka dendi?

_____

3. Vinke adananga?

_____



**Copyright © Ministry of Education, Arts and Culture.**
All rights reserved. No part of this specific publication may be reproduced without prior permission.

5

# Is the following a statement or a question? / Tjanga ashi ovino vina kukwamoko ne ntanto ndi lipuro.

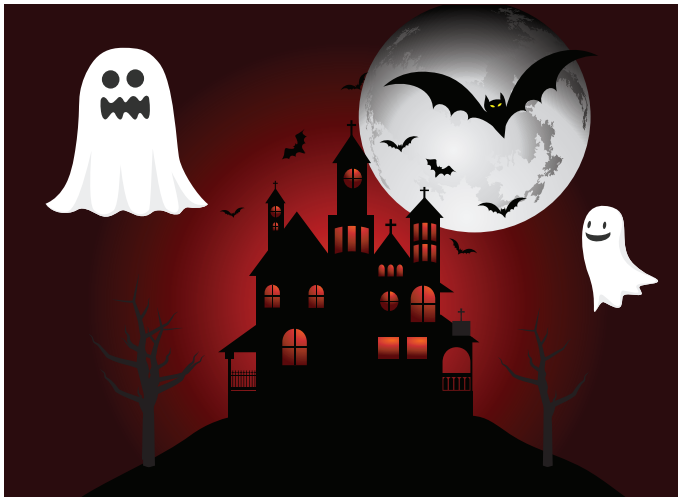

Read the sentences and say whether its a question or a statement.
Put a cross next to 'S' if its a statement and a cross next to 'Q' if its a question.

Varura ndjira nakutanta ashi yayo lipuro ndi ntanto. Tura (X) pepi na 'N' ntjeneshi yayo ntanto ntani tura (X) pepi na 'L' ntjeneshi lipuro.

1. How many windows do you see / Makende mangashi ghuna kumona

2. The ghost is white in colour / Ghurumba waghukenu

3. The moon is shining bright / Kakwedi kuna kutwera shiri

4. Do you see the flying bats / Kuna kumona tupukupuku tunakutuko ndi

5. The tree is behind the house / Shitondo kuna kara kuruku rwandjugho

6. Can you see any leaves on the tree / Kuna kumonako mahako kushitondo ndi

7. The house looks very spooky / Oyi ndjugho kutjilita shiri

| | |
|---|---|
| S/N ☐ | Q\L ☐ |
| S/N ☐ | Q\L ☐ |
| S/N ☐ | Q\L ☐ |
| S/N ☐ | Q\L ☐ |
| S/N ☐ | Q\L ☐ |
| S/N ☐ | Q\L ☐ |
| S/N ☐ | Q\L ☐ |

Now go back and punctuate each of the sentences.
Add a '?' for all the questions and a '.' for all the statements. /
Vyuka ghukature viyivito varuro mukehe ndjira.
Tura ko '?' ntjeneshi lipuro ntani tura ko '.' Ntjeneshi ntanto.



Ministry of Education, Arts and Culture
Capricorn Foundation
**Copyright © Ministry of Education, Arts and Culture.**
All rights reserved. No part of this specific publication may be reproduced without prior permission.
My Zone ONLINE SCHOOL

5

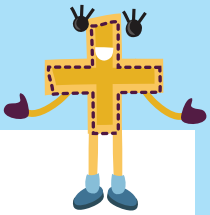

Complete the train sum. /
Manita lihina lyavivarero.

Start here /
Varekera kuno

[ 2 ] +2 [ ] +1 [ ]

↓

double / viripita

↓

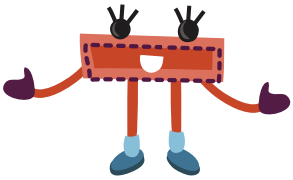

← [ ] -3 [ ] +2 [ ] halve / kahepita [ ]

↓

double / viripita

↓

→ [ ] halve / kahepita [ ] +1 [ ]

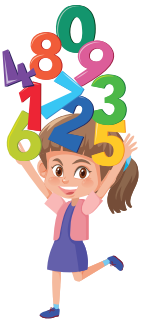

end here /
shayera mpopano





**Copyright © Ministry of Education, Arts and Culture.**
All rights reserved. No part of this specific publication may be reproduced without prior permission.

# Being safe / Kukara nawa

## Vocabulary / Ghushwinkango

Read the vocabulary words. / Varura maghushwinkango.

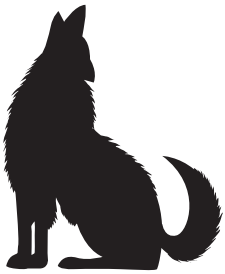

wolf / mbwawa

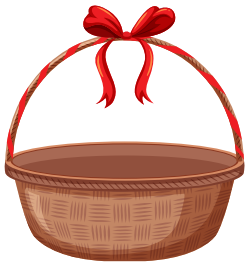

basket / shikumba

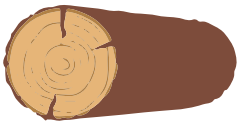

wood / lighowa

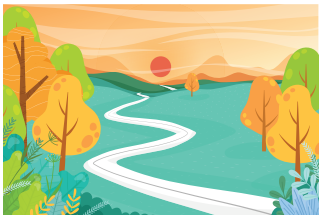

path / ndjira

Fill in the missing letters

_____ol_____

b_____sk_____t

w_____ _____d

p_____th

n_____s _____

Yudamo ndanda dina piromo

Mb_____aw_____

S_____ik_____m_____a

Li_____h_____wa

Nd_____ir_____

Search the vocabulary words.

| | | | | | |
|---|---|---|---|---|---|
| b | a | s | k | e | t |
| i | k | w | o | o | d |
| p | a | t | h | m | o |
| s | w | o | l | f | r |

Shana maghushwinkango mushimbangu

| | | | | | | | |
|---|---|---|---|---|---|---|---|
| m | a | n | d | j | i | r | a |
| i | l | i | g | h | o | w | a |
| m | b | w | a | w | a | p | c |
| s | h | i | k | u | m | b | a |





**Copyright © Ministry of Education, Arts and Culture.**
All rights reserved. No part of this specific publication may be reproduced without prior permission.

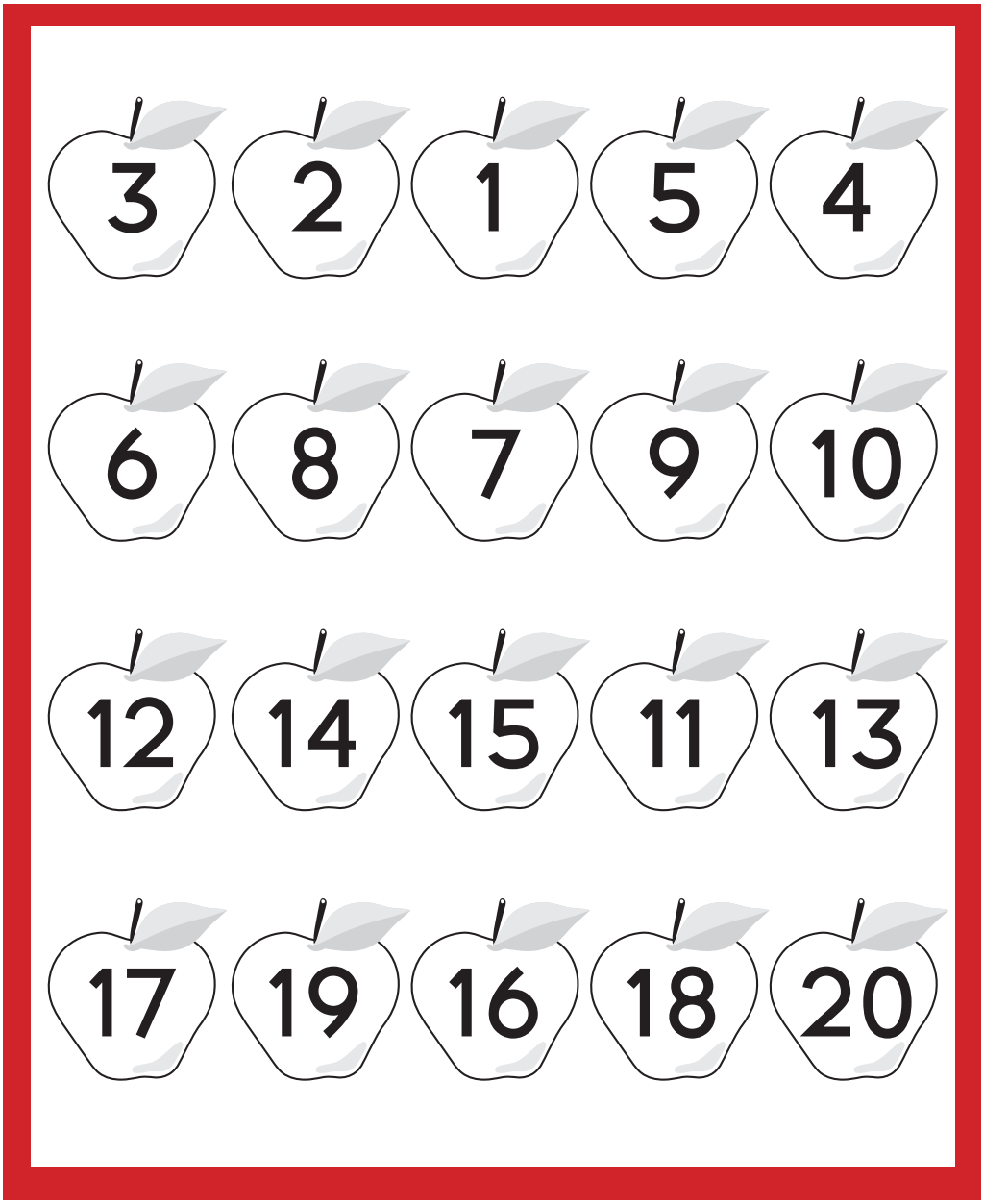

1

# Odd and even numbers / Nomoradiroshetakano nanomorashetakano

Colour the appels with odd numbers red.
Colour the appels with even numbers green. /
Kwita ndombwe yayigeha apura dina karo nanomoradiroshetakano.
Kwita ndombwe yashinamahako apura dina karo nanomorashetakano.

**Copyright © Ministry of Education, Arts and Culture.**
All rights reserved. No part of this specific publication may be reproduced without prior permission.

# English Activity

1

## Sight words

Read: he she I am

Trace it:

he he

she she

I I

am am

Write it:

Find and circle the sight words:

| | | |
|---|---|---|
| at | I | he |
| she | my | is |
| am | the | on |





**Copyright © Ministry of Education, Arts and Culture.**
All rights reserved. No part of this specific publication may be reproduced without prior permission.

2

# Number bonds / Lituro kumwe lyanomora

0 1 2 3 4 5 6 7 8 9 10

Fill in the missing numbers to make 10. /
Yudamo nomora dina piromo ghuruwane 10.

7 + ____ = 10  9 + ____ = 10  4 + ____ = 10

8 + ____ = 10  5 + ____ = 10  10 + ____ = 10

Fill in the missing facts. / Yuda mavango ghamuporongwa.
10 is 1 more than / 10 ghungi na 1 ku 9

| | |
|---|---|
| 10 is _____ more than 7<br>10 ghungi na _____ ku 7 | 10 is _____ more than 8<br>10 ghungi na _____ ku 8 |
| 10 is _____ more than 5<br>10 ghungi na _____ ku 5 | 10 is _____ more than 6<br>10 ghungi na _____ ku 6 |
| 10 is _____ more than 3<br>10 ghungi na _____ ku 3 | 10 is _____ more than 4<br>10 ghungi na _____ ku 4 |
| 10 is _____ more than 1<br>10 ghungi na _____ ku 1 | 10 is _____ more than 2<br>10 ghungi na _____ ku 2 |

Join up the pair of numbers that add up to 10. /
Gwanikilita nomora dakukupa 10.

| | | | | |
|---|---|---|---|---|
| 5 | 8 | 2 | 3 | 9 |
| 5 | 4 | 6 | 7 | 1 |



Ministry of Education, Arts and Culture
NAMIBIAN COMMUNITY TRUST
**Copyright © Ministry of Education, Arts and Culture.**
All rights reserved. No part of this specific publication may be reproduced without prior permission.
ONLINE SCHOOL

# English Activity

**2**

## Revise Phonics

Trace

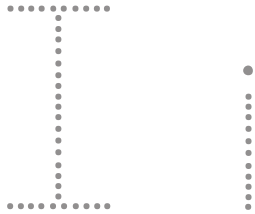

Draw a line from the circle to the images that begin with the letter i

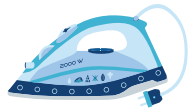

iron

Ii

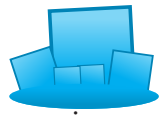

ice

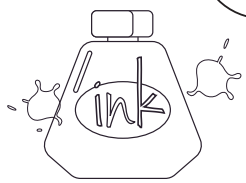


ink

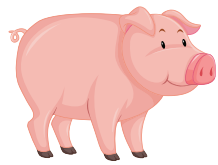

pig

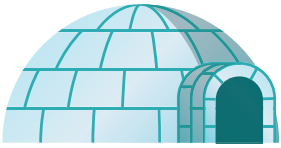

Circle the i's in the sentence.

Ida eats ice cream in an igloo.

Trace

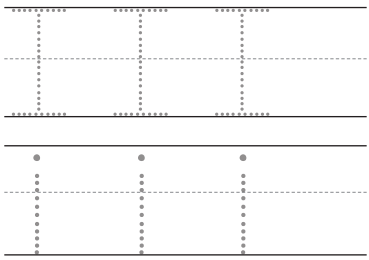

Trace and read the word.

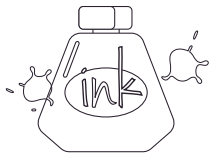


ink

ink

ink

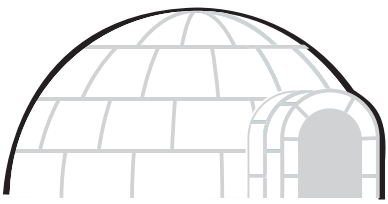

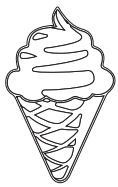

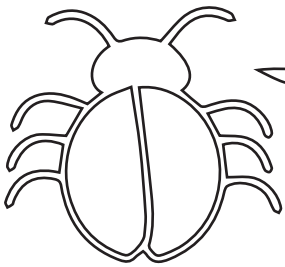

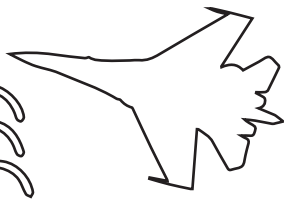

Colour the pictures that start with the letter 'i':
Insert of pics of : ice cream, igloo, insect, ink and jet.

**Copyright © Ministry of Education, Arts and Culture.**
All rights reserved. No part of this specific publication may be reproduced without prior permission.

# Number 18 / Nomora 18

2

Shivike 18

Ntambundunge 1

## Colour in / Kwita ndombwe

18

## Make 18 dots on the dice / Ruwana vindomo 18 muvimbangu

## Clircle the word seventeen / Dingilika nkango ronantantatu

eighteen/ronantantatu
fourteen/ronane
fifteen/ronatano
sixteen/ronantayimwe
nineteen/ronantane

## Trace / Dekera

18 18 18

ronantantatu

## Write / Tjanga

## Colour in 18 triangles / Kwita ndombwe maghuta 18

## Colour in 18 blocks / Kwita ndombwe vimbangu 18

## Colour in the number 18 / kwita ndombwe nomora 18

| | | | | |
|---|---|---|---|---|
| 18 | 19 | 18 | 17 | 18 |
| 20 | | 12 | | 16 |

## Before and after 18 / Kuruku nakumeho

| | | |
|---|---|---|
| | 18 | |



**Copyright © Ministry of Education, Arts and Culture.**
All rights reserved. No part of this specific publication may be reproduced without prior permission.

# English Activity

3

## Phonics

Trace

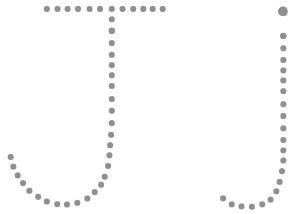

Circle the j's in the sentence.

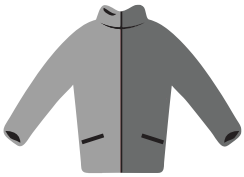

Jack jogs with jewelery in his jacket.

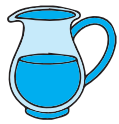

Draw a line from the circle to the images that begin with the letter 'j':

jug

Jj

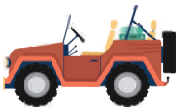

jeep

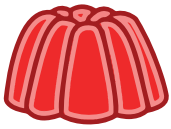

jelly

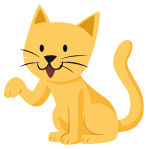

cat

Trace

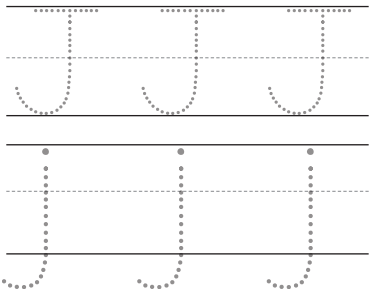

Trace and read the word.

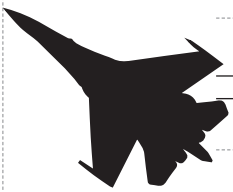

jet

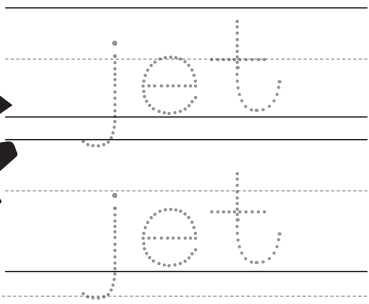

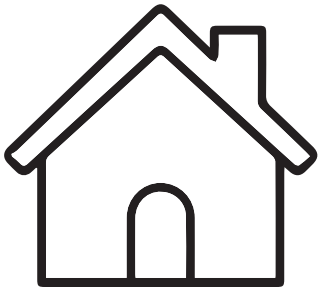

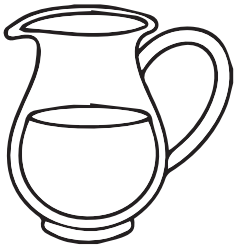

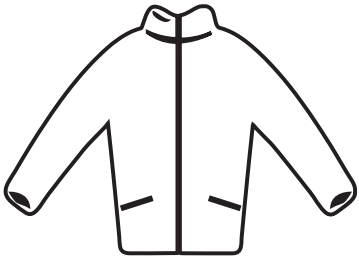

Colour the pictures that start with the letter 'j':

Shivike 18

Ntambundunge 1



**Copyright © Ministry of Education, Arts and Culture.**
All rights reserved. No part of this specific publication may be reproduced without prior permission.

3

# Mass: Balance and compare / Mukumo: Kushetakanita

Colour the objects that are heavy. / Kwita ndombwe vininke vyaghudito.

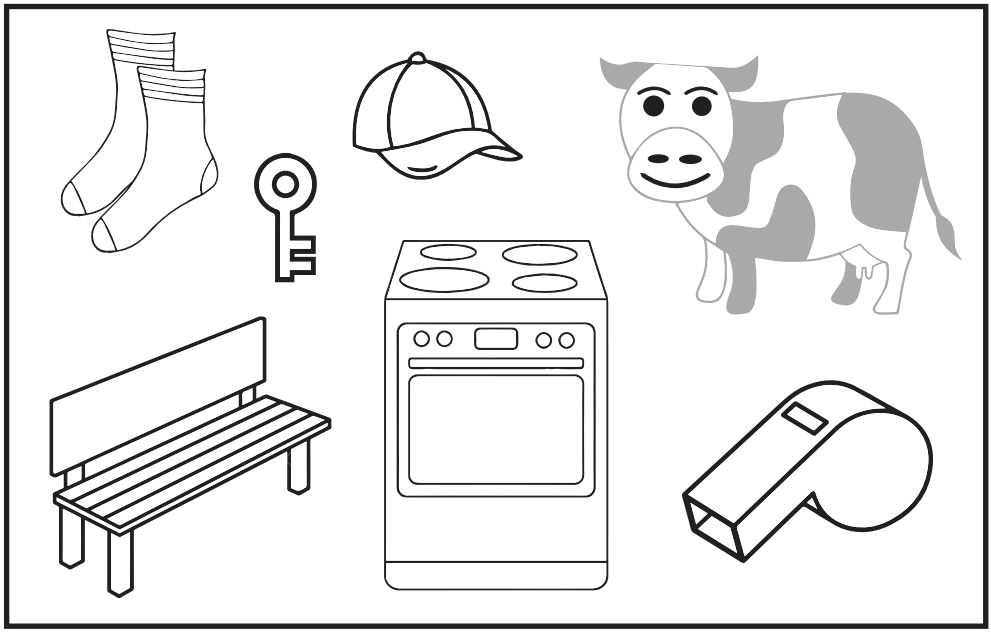

Colour the objects that are light. / Kwita ndombwe vininke vyaghureru.

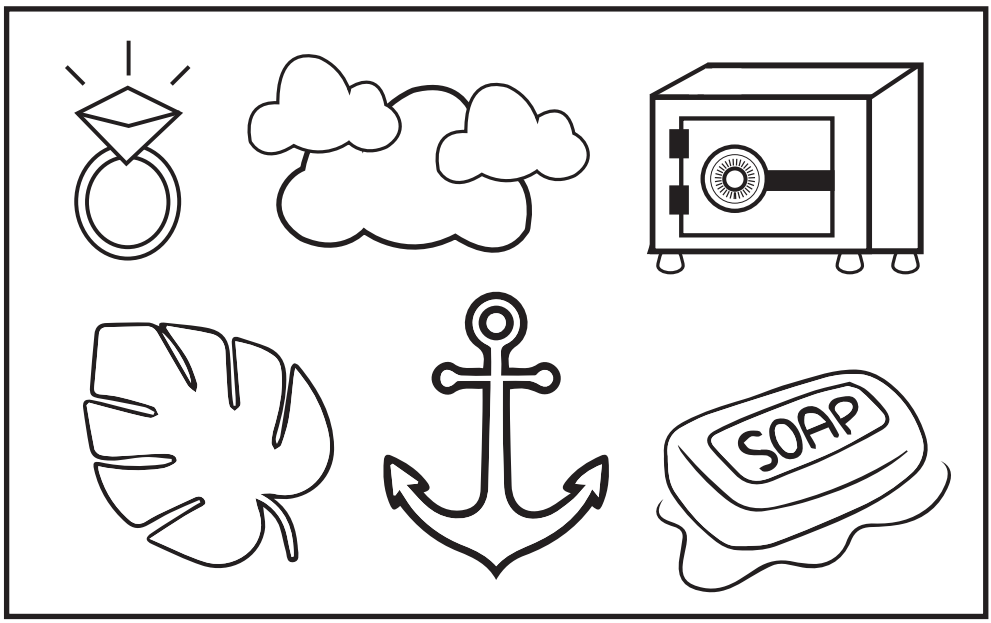






**Copyright © Ministry of Education, Arts and Culture.**
All rights reserved. No part of this specific publication may be reproduced without prior permission.

# Days of the week / Mayuva ghamushivike

Read and write the days of the week: / Varura nakutjanga mayuva ghamushivike:

| | |
|---|---|
| Sunday / Shundaha | ..... |
| Monday / Mandaha | ..... |
| Tuesday / Uviri | ..... |
| Wednesday / Utatu | ..... |
| Thursday / Une | ..... |
| Friday / Utano | ..... |
| Saturday /Mapeghu | ..... |

1. What day is:

a) before Monday? b) after Friday? c) before Wednesday?

..... ..... .....

2. Count the letters in:

a) Tuesday: b) Thursday: c) Saturday:

..... ..... .....

---

1. Liyuva munke lya:

a. Kumeho yaMandaha? b. kuruku rwaUtano? c. kumeho yaUtatu?

..... ..... .....

2. Vara ndanda mu:

a. Uviri: b. Une: c. Mapeghu:

..... ..... .....





**Copyright © Ministry of Education, Arts and Culture.**
All rights reserved. No part of this specific publication may be reproduced without prior permission.

# English Activity

4

Read the words in each pot.
Circle the words that rhyme:



**ran**

let can rub
bin fan pan dot
man fat tan
ton rut

**log**

bog hug hog
met dog jog pat
bit mop smog
bit fog

**ted**

bed wed run
hen cat jot led
fed tip wig
rug jog

**pit**

bug wit hit
bit pen jet
bat sit lap
run fit



**Copyright © Ministry of Education, Arts and Culture.**
All rights reserved. No part of this specific publication may be reproduced without prior permission.

# 3D shapes / Vishwi vyavitatu 3D

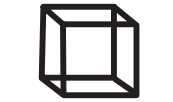

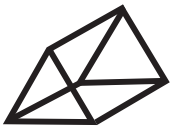

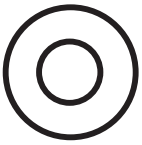

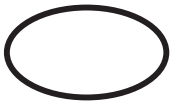

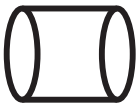

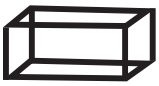

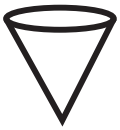

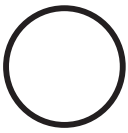

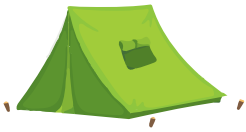

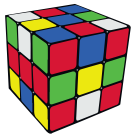

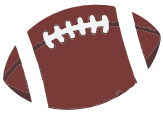

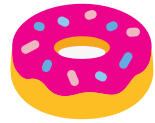

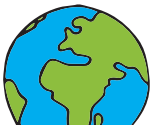

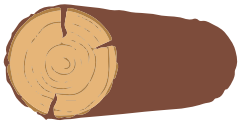

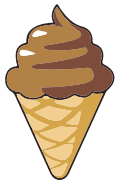

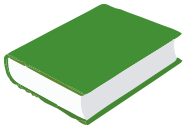

Match the shape with the correct objects. /
Gwanikilkita vishwi nashininke shaghushiri namutunda.

Shivike 18

Ntambundunge 1



**Copyright © Ministry of Education, Arts and Culture.**
All rights reserved. No part of this specific publication may be reproduced without prior permission.

4

# Plurals / Pashingi

Write the plural forms of the given nouns. /
Tjanga nkangodina dino pashingi.

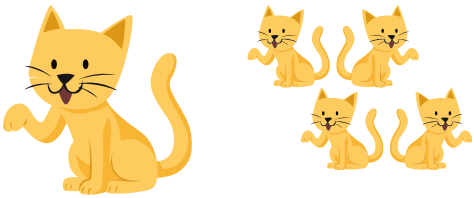

cat/mbishi _____

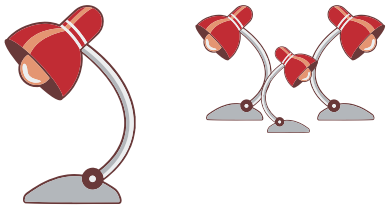

lamp/ ramba _____

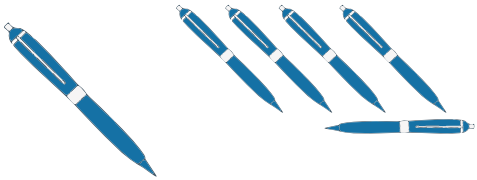

pen/shitjangito _____

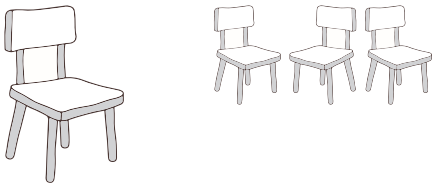

chair/shipuna _____

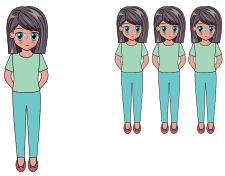

girl/mukadona _____

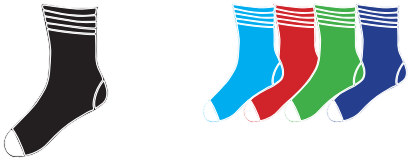

sock/shikoghushe _____

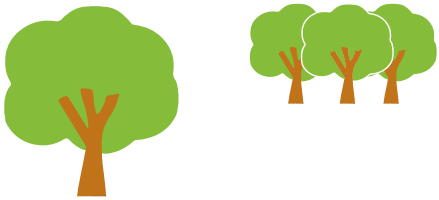

tree/shitondo _____

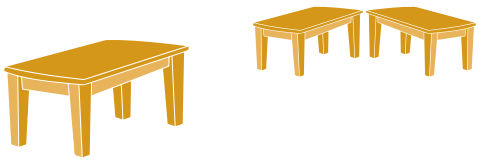

table/ntishe _____

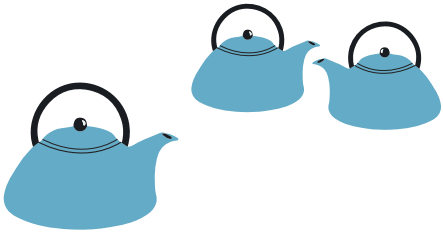

kettle/shiketifa _____

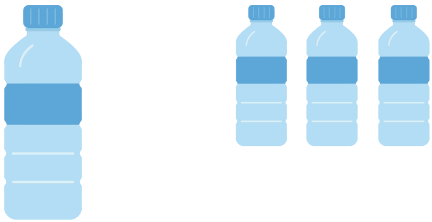

bottle/shindini _____

Shivike 18

Ntambundunge 1



**Copyright © Ministry of Education, Arts and Culture.**
All rights reserved. No part of this specific publication may be reproduced without prior permission.

# Question words: Who, What and Where / Nkango dakupulita: Are, Vinke naKuni.

Who? What? Where?
Molly went to a shop. She bought some clothes for herself.
The shop was in a mall.

Who went to the shop?
a) Molly b) Sam c) Mom

What did she buy?
a) car b)clothes c)snow

Where was the shop?
a) mall b)beach c) street

Are? Vinke? Kuni?
Moli kunayendi kushitora. Ghuye kuna kaghura vyuma vyendi.

Are ana yendo kushitora?
a) Moli b) Sema c) Nane

Vinke ana kaghura?
a) shihaghuto b) vyuma c)ndaghu

Kuni shakara shitora?
a) kuliharango b) paliyenga c) mushitaghura

Write questions using the following words:/ Tjanga mapuro mukuruwanita nkango dino dina:

What: / Vinke: .....

.....

Where: /Kuni: .....

.....





**Copyright © Ministry of Education, Arts and Culture.**
All rights reserved. No part of this specific publication may be reproduced without prior permission.

5

# Problem Solving / Kumahura maghudito

1.There are 10 pies. The wolf ate 7 pies. How many pies are left? / Kuna kara dimungome 10. Mbwawa anali po dimungome 7. Dimungome ngashi dina hupopo?

.....

.....

2. I have 7 pens. Mother gives me 3 more pens. How many pens do I have altogether? / Ame kuna kara navitjangito 7. Nane mbyo ana mpa nka vitjangito 3. Vitjangito vingashi nakara navyo navintje kumwe?

.....

.....

3. There are 8 birds sitting on a wire. 4 birds fly away. How many birds are left? / Vidira 8 kuna tembere pandarate. Vidira 4 vina tuka po. Vidira vingashi vina hupopo?

.....

.....

4. Pam has 5 marbles. She win 3 more marbles. How many marbles does Pam have altogether? / Kakuru kuna kara nabara 5. Ghuye mbyo ana venene nka bara 3. Bara ngashi ana kara nado Kakuru nadintje kumwe?

.....

.....





**Copyright © Ministry of Education, Arts and Culture.**
All rights reserved. No part of this specific publication may be reproduced without prior permission.

# Success begins with education

Parents will be able to visit the website and watch daily videos or they can subscribe to our Zoshy Telegram channel to receive daily videos. One can also download the PDF version of the book on the website. Also watch our daily show on Active Kids to watch your favourite lessons.

ONLINE

https://t.me/zoshyonline

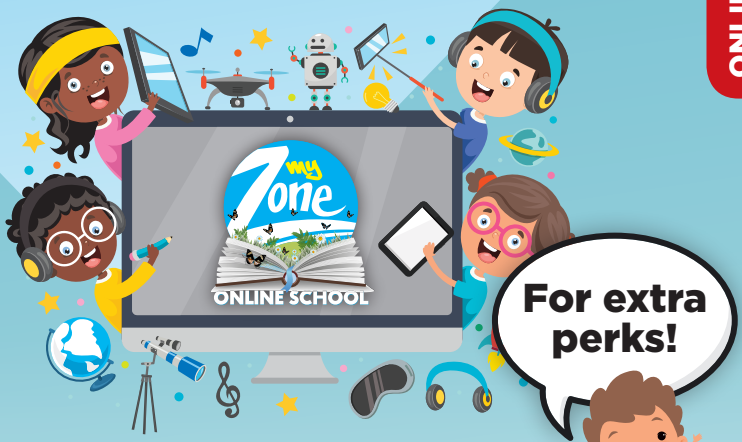


How does it work?

## Register at zoshy

You can save your favourite lessons and find them easier

## Easy peasy steps to follow

**Step 1:** Find us at www.zoshy.online or scan the QR code
**Step 2:** Find your grade and select the year
**Step 3:** Choose your language
**Step 4:** Choose the week you want to learn out of
**Step 5:** Choose lessons from what lessons there are
**Step 6:** Download booklet if you do not have it
**Step 7:** Watch and follow the teacher as she explains what to do in the book
**Step 8:** Follow us on Facebook (Zoshy & Active Kids ) to never miss a video
**Step 9:** Subscribe to our Zoshy Telegram channel if you want to recieve daily updates

www.zoshy.online

**In collaboration with the Ministry of Education, Arts and Culture**

PRINT

**1**

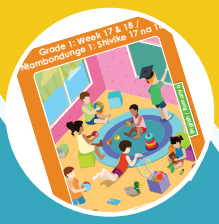

Turn the booklet to landscape.

**2**

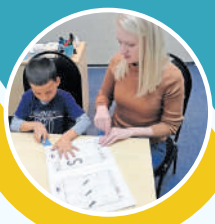

Take a ruler & tear the booklet at the top long fold.

**3**

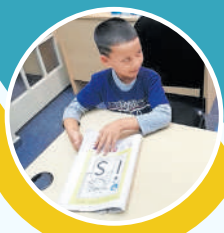

Fold the booklet in half.

**4**

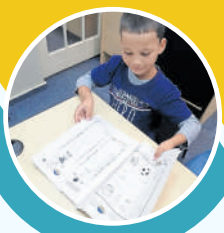

The learning journey can start.

## STEPS
HOW TO TEAR & USE THE BOOKLET

Ministry of Education Arts and Culture

NAMIBIAN COMMUNITY TRUST

Capricorn Foundation

My Zone ONLINE SCHOOL

ACTIVE KIDS

# Weni omo ghuvura KURARA LIPENDA

**Popera vaghunyoye, kupopere naghumoye**

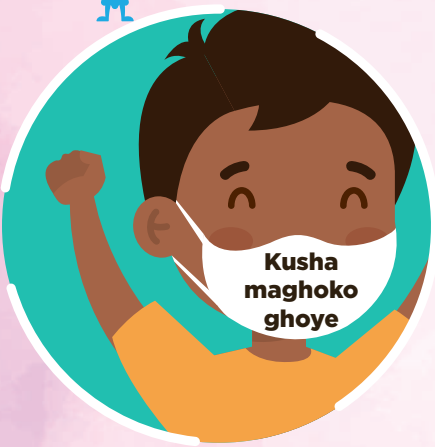


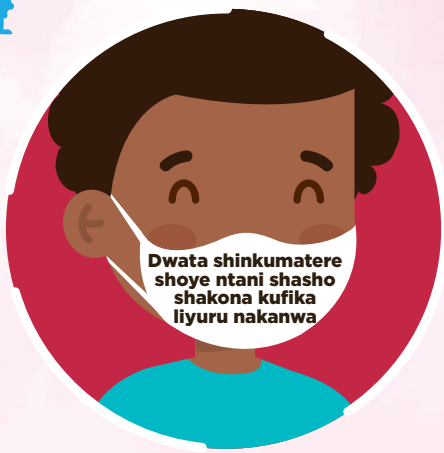


MAPENDA NAGHANTJE

**KUDWATA**

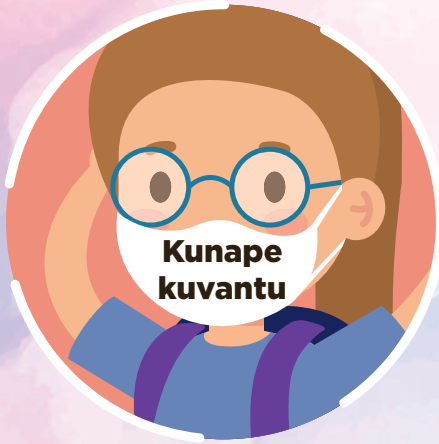


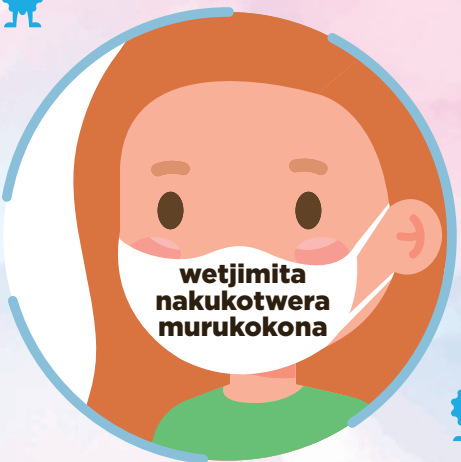