Grade 1: Week 23 & 24 / Ntambondunge 1: Shivike 23 na 24

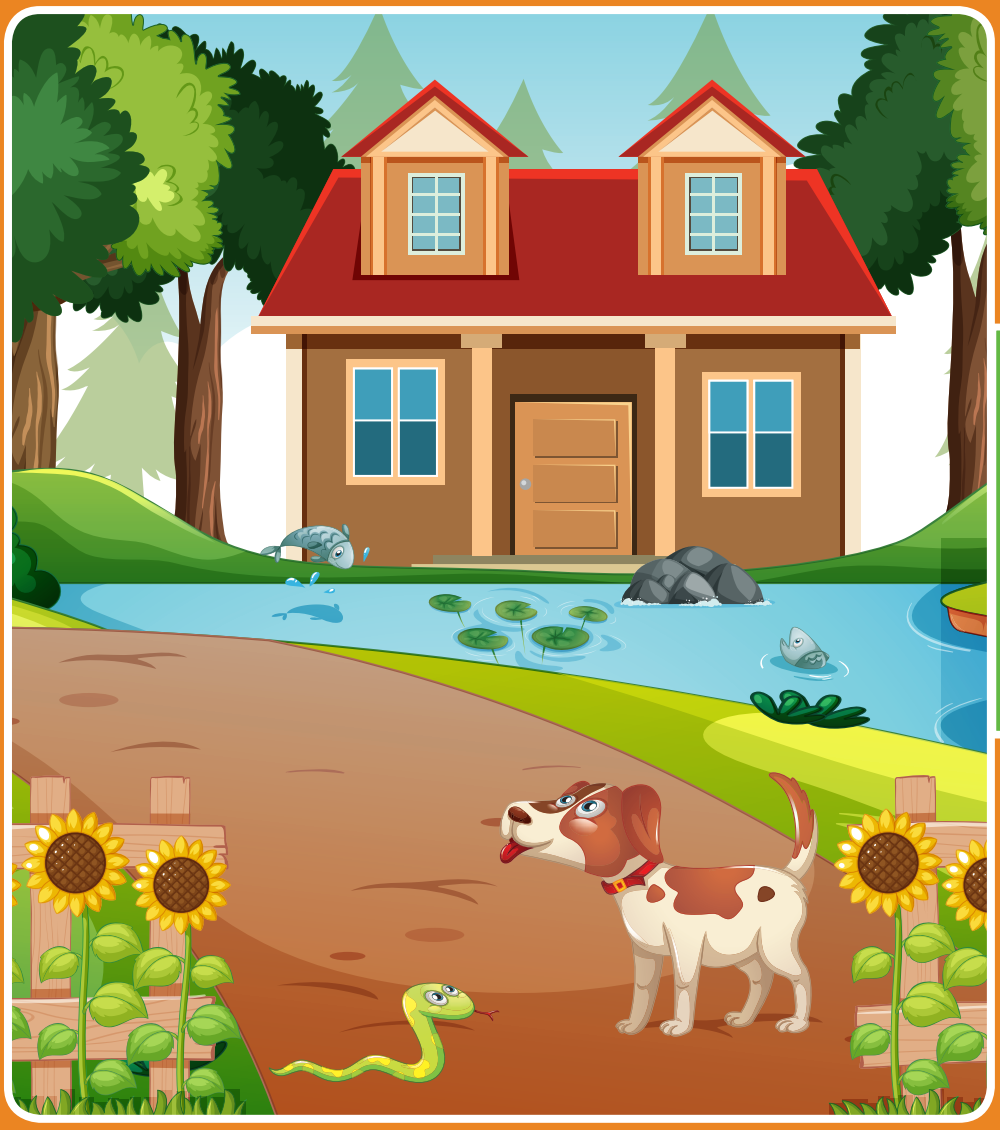

English / Rumanyo

Spring & Animals / Kwenye navikorama

Ministry of Education, Arts and Culture
NAMIBIAN COMMUNITY TRUST
Capricorn Foundation
unicef for every child
ONLINE SCHOOL

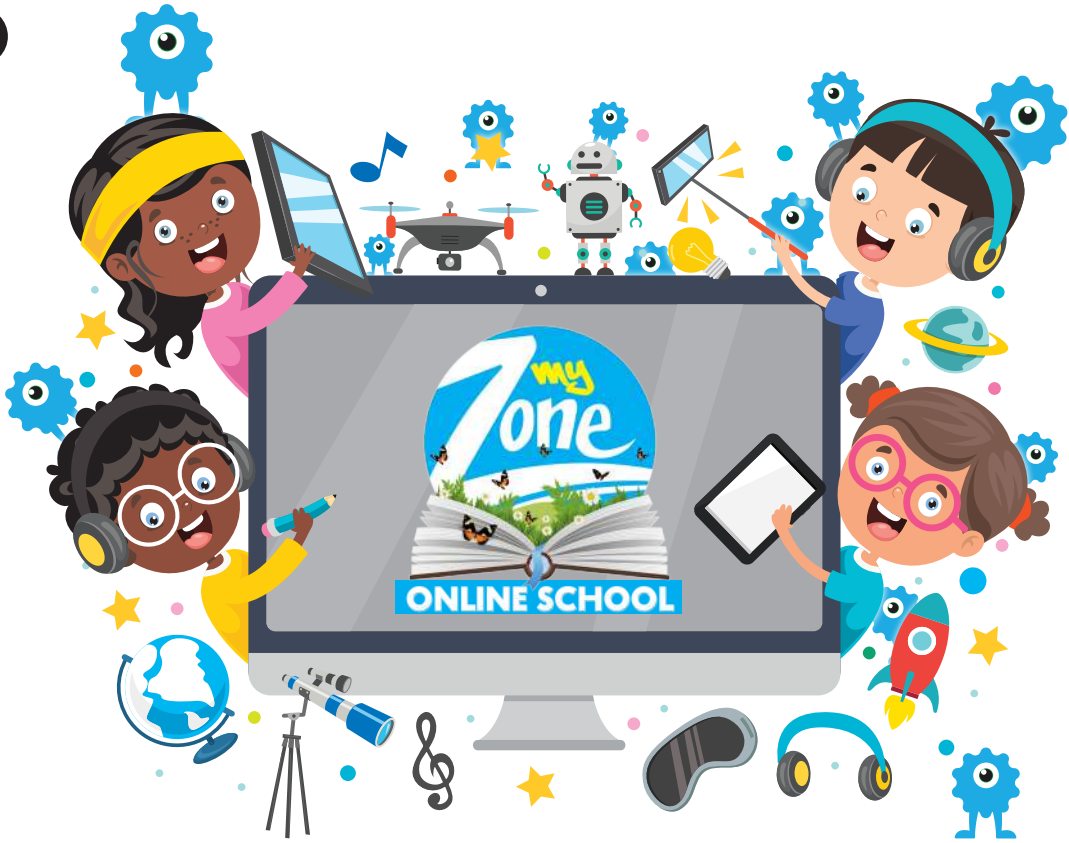

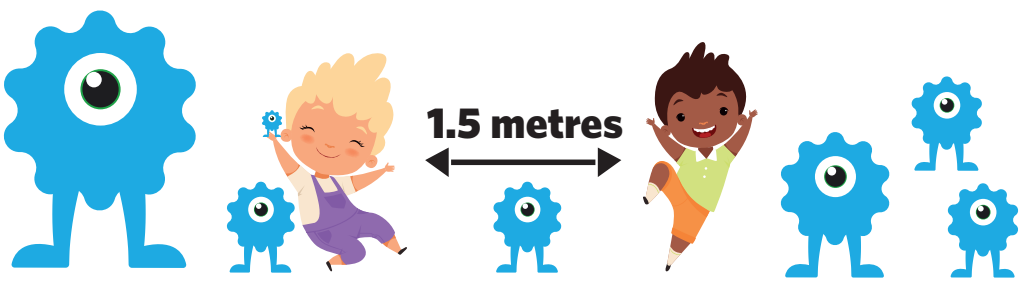

1	2	3	4	5

These numbers indicate which day you can complete each worksheet! But if you want to, you can work ahead and do the rest as well.

This publication is a collaboration between the Ministry of Education, Arts and Culture and Namibia Media Holdings. This publication is sponsored by the Ministry.

Copyright © Ministry of Education, Arts and Culture. All parts of this publication cannot be reproduced, stored in a retrieval system or transmitted in any form or by any means, electronic, mechanical, photocopying, recording or otherwise without prior permission of the Ministry of Education, Arts and Culture or the Publisher.

Production by: Namibia Media Holdings NMH NAMIBIA MEDIA HOLDINGS **Printing: Newsprint Namibia** newsprint NAMIBIA

The Ministry of Education, Arts and Culture
www.moe.gov.na

Reading comprehension / Kuvarura nalikwatoghano

Read the story and answer the questions. /
Varura shitimwitira nakulimburura mapuro.

Spring garden

John has a flower garden.
He waters his flower garden every day.
First, he gets his watering can.
Next, he fills it with water.
Then, he goes outside to his garden.
Finally, he waters his sunflowers.

Shipata shapakwenye

Joni kwakara nashipata shadimucuko.
Ghuye kutekera shipata shendi kehe liyuva.
Pakuhova, ghuye kudamuna shihemere shakutekilita,
Ntani atura mema mushihemere nakurupuka pandje ayende kushipata.
Paghuhura ghuye kutekera dimucuko dendi.

1. When does this story take place? /
Ruvede munke shashorokire shitimwitira shino?

_____

2. Who is the main character? /
Are vatimwitira mushitimwitira shino?

_____

3. What does he use to water his garden? /
Vinke aruwanitanga Joni mukutekera shipata shendi?

_____

Copyright © Ministry of Education, Arts and Culture.
All rights reserved. No part of this specific publication may be reproduced without prior permission.

Counting/ Kuvara

1

1.

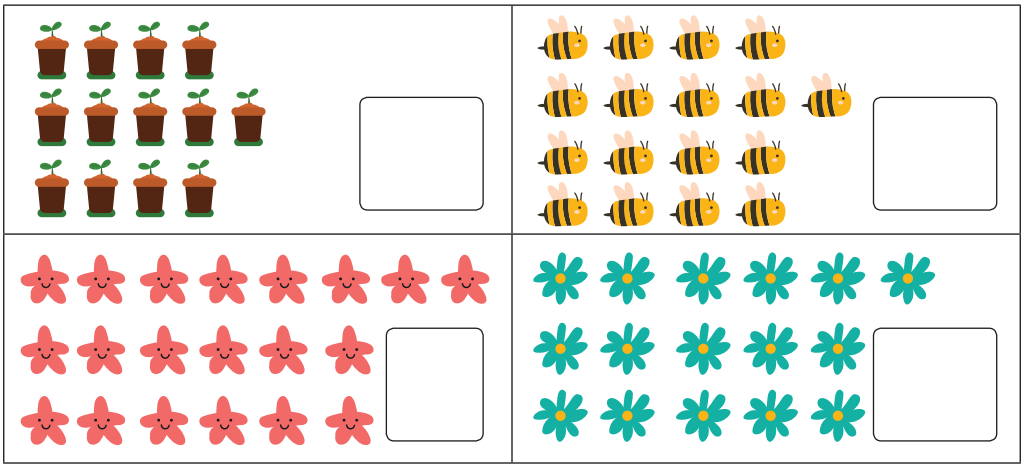

Count the following objects and write the number in the block. / Vara vininke vino nakutjanga lilimbururo mushimbangu.

2. Count on and back in 10's. / Vara kumeho nakangaranyima mu 10.

a) 20 30 40 ◯ ◯ ◯

b) 25 35 ☐ ☐ ☐ ☐

c) 92 82 ◯ ◯ ◯ ◯

d) 71 ☐ ☐ ☐ ☐ ☐

Copyright © Ministry of Education, Arts and Culture.
All rights reserved. No part of this specific publication may be reproduced without prior permission.

Doubling and halving / Kuviripita nakukahepita

1

1.

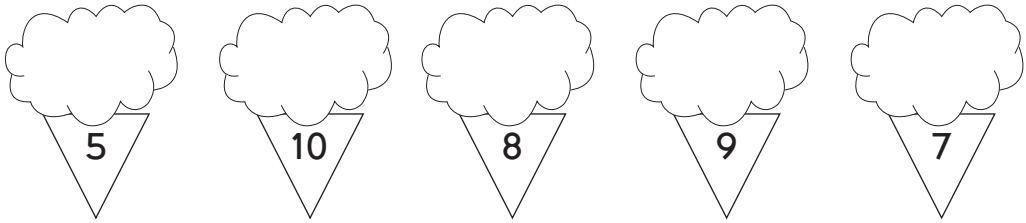

Double the numbers and fill it in on top of the ice-cream. / Viripita kehe nomora nakutjanga lilimbururo kuwiru ya eyishi.

2. Halve the numbers and fill it in the block. / Kahepita kehe nomora nakutjanga lilimbururo mushimbangu

10	2	8	6 .....

3. Complete: / Manita:

Number/ nomora	Halve/ Kahepita	Double/ viripita
2	1	2
4		
10		
12		
16		

Copyright © Ministry of Education, Arts and Culture.
All rights reserved. No part of this specific publication may be reproduced without prior permission.

Vocabulary/ Ghushwinkango

2

Read the vocabulary words. /
Varura ghushwinkango:

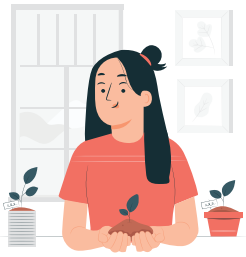

grow / kukura

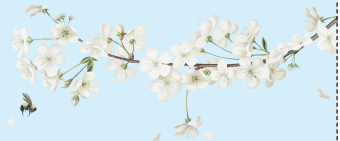

blossoms / kutemuna

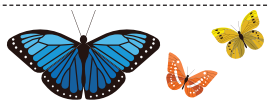

butterflies / mambimbidi

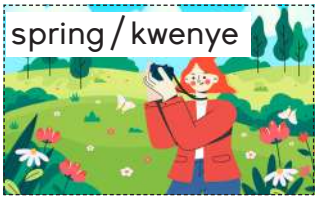

spring / kwenye

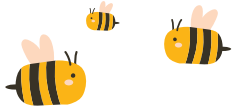

bees / mpuka

Fill in the missing letters:

bl ___ ss ___ ms

b ___ tt ___ rflies

gr ___w

sp___ ing

b___ es

Yudapo ndanda dina piropo:

K___ t___ m___ n

M___ m ___ i___ bi___ d___

K ___k___r___

K___ en___

Mp___ k___

Search the vocabulary words.

b	u	t	t	e	r	f	l	i	e	s
c	b	g	r	o	w	r	m	o	n	u
l	d	e	f	s	b	e	e	s	r	l
m	g	h	l	s	p	r	i	n	g	r
s	l	f	b	l	o	s	s	o	m	s

Shana ghushwinkango mushimbangu.

s	M	o	k	u	k	u	r	a	e	r	s
f	P	r	v	h	u	l	e	n	t	e	l
k	U	t	e	m	u	n	a	l	s	e	r
d	K	w	e	n	y	e	e	m	p	p	p
m	a	m	b	i	m	b	i	d	i	y	r

Ntambondunge 1

Shivike 23

Ministry of Education, Arts and Culture

NAMIBIAN COMMUNITY TRUST

Copyright © Ministry of Education, Arts and Culture.
All rights reserved. No part of this specific publication may be reproduced without prior permission.

ONLINE SCHOOL

Sight words/Nkangomonayiko

2

Read: where what

Trace it:

where

what

Write it:

Find and circle the sight words.

on

what see I

where we play

Read each sentence.
Circle the sight words.

1. This is where I learned to ride my bicycle.
2. I want to see what they are doing.

Varura: Kuni vinke

Dekera :

kuni

vinke

Tjanga:

Shana nakudingilika nkangomonayiko.

atwe kukenga ame

vinke

Kuni pa kudanaghuka

Varura kehe ntanto.
Dingilika nkango monayiko

1. Ove kuni wakushongera kushinga mbashikora.
2. Nashana kumona ashi vinke vana kuruwana.

Write your own sentences using the sight words. /
Tjanga ntanto yanaghumoye mukuruwanita nkangomonayiko.

Copyright © Ministry of Education, Arts and Culture.
All rights reserved. No part of this specific publication may be reproduced without prior permission.

Computation / Kuvara

Identify the number pattern and fill in the missing numbers. / Dimburura mapi ghanomora nakuyudapo nomora dina piropo.

a. 4, 6, 8, 10, 12, _____, _____, _____, _____, _____.

b. 11, 13, 15, 17, 19, _____, _____, _____, _____, _____.

c. 22, 24, 26, 28, 30, _____, _____, _____, _____, _____.

d. 10, 20, 30, 40, 50, _____, _____, _____, _____, _____.

e. 5, 10, 15, 20, 25, _____, _____, _____, _____, _____.

f. 6, 7, 8, 9, 10, _____, _____, _____, _____, _____.

g. 23, 25, 27, 29, 31, _____, _____, _____, _____, _____.

h. 98, 97, 96, 95, 94, _____, _____, _____, _____, _____.

i. 78, 76, 74 72, 70, _____, _____, _____, _____, _____.

j. 100, 90, 80, 70, 60, _____, _____, _____, _____, _____.

NAMIBIAN COMMUNITY TRUST

Copyright © Ministry of Education, Arts and Culture.
All rights reserved. No part of this specific publication may be reproduced without prior permission.

ONLINE SCHOOL

3

English Activity

Phonics

Say the name of each picture, colour the beginning, middle and ending sounds. Write the word.

Picture	Colour	Write
	f i g b u s	bug
	s e g n a t	
	p i b r u g	
	w o n d a g	
	h u n p a t	
	l a g i o n	
	p a t r e n	
	n e t h o n	
	l e t j a b	
	f e n t a p	

Copyright © Ministry of Education, Arts and Culture.
All rights reserved. No part of this specific publication may be reproduced without prior permission.

English Activity

Rhyming words

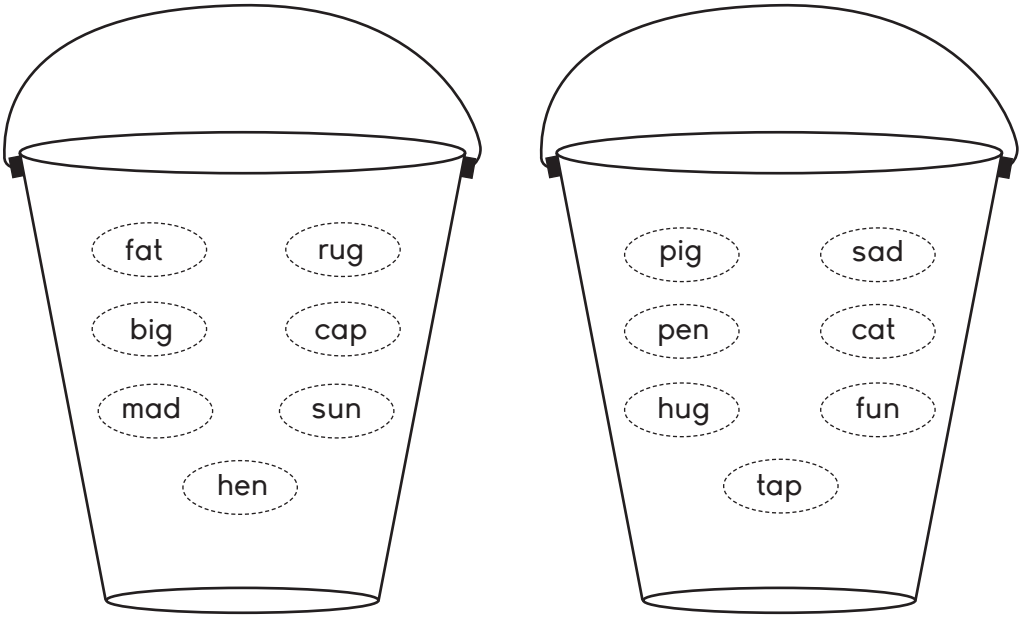

Take a word from each bucket that rhymes:

1. fat and cat
2. _____ and _____
3. _____ and _____
4. _____ and _____
5. _____ and _____
6. _____ and _____
7. _____ and _____

Copyright © Ministry of Education, Arts and Culture.
All rights reserved. No part of this specific publication may be reproduced without prior permission.

3

Sharing / Kutapera

1. Division by repeated subtraction. /
Kutapera kwakughupaghupamo vyakushetakana.

a. 10 – 5 – 5 = ☐

d. 10 – 5 = ☐

b. 6 – 2 – 2 – 2 = ☐

e. 2 – ☐ = 0

c. ☐ – 2 – 2 – 2 – 2 = 0

f. ☐ – 2 – 2 = 0

2.

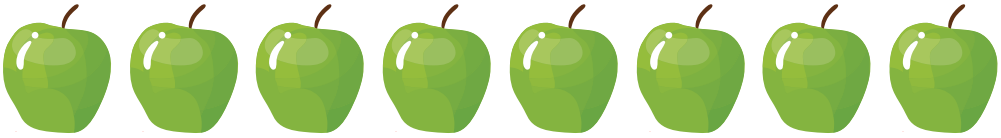

Sara and Shaun both like apples. Share these apples equally between them.
/ Sara naShihungu navantje kwahora apura. Vashetakanite kuvatapera apura dino.

3.

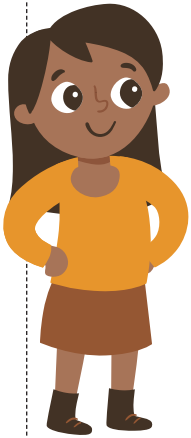

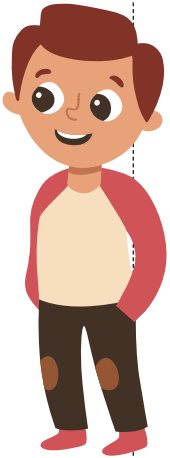

Draw the apples to show how many each will get. /
Faneka apura ghuneghede ashi ngashi awana keheghuno.

Copyright © Ministry of Education, Arts and Culture.
All rights reserved. No part of this specific publication may be reproduced without prior permission.

4

'What' and 'where' questions. / Mapuro gha "vinke" na "kuni".

Read the story and answer the questions./
Varura shitimwitira nakulimburura mapuro.

My Teddy Bear

I lost my teddy bear.
First, I looked for it on the bed.
It was not there.
Next, I looked for it in the toy box. It was not in there.
Then, I looked for it on the table. It was not there.
My teddy bear was in the tub.

Shipopisha shande

Ame kani kombanita shipopisha shande.
Pakuhova, ame kani shishana pambete. Kapi kanishiwana po.
Kani shishana nka mushimbangu shakutura vipopisha.
Mbyo kani kenge nka pantishe.
Shipopisha shande kashikara mulitemba lyakuyowanena.

1. What did the child lose? /
Vinke ana kombanita mwanuke?

_____

2. What is the story about? /
Kuni shahamena shitimwitira shino?

_____

3. Where did the child look for his teddy bear first?
Kuni kashishanene shipopisha mwanuke ghuno pakuhova?

_____

4. Where was the teddy bear?
Kuni kashikara shipopisha?

_____

Copyright © Ministry of Education, Arts and Culture.
All rights reserved. No part of this specific publication may be reproduced without prior permission.

Problem Solving / Kumahura maghudito

4

1.

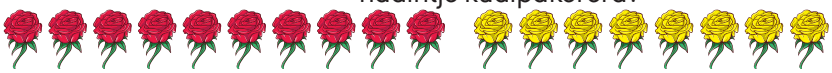

There are 10 red roses and 8 yellow roses. How many roses are there altogether? / Pana kara dimucuko dadigeha 10 nadimucuko dashinalihenga 8. Dimucuko ngashi nadintje kudipakerera?

____ + ____ = ____

2.

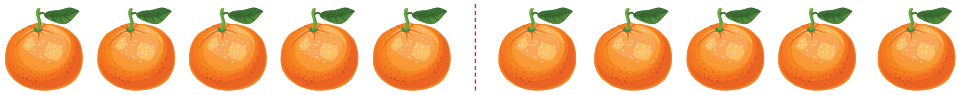

Ava has 10 oranges. She shares them equally between her and Cathy. How many oranges will each one get? / Eva ana kara namaguni 10. Ghuye mbyo ana ghakutapere naghunyendi Mbuto. Maguni mangashi awana kehe ghuno?

____ ÷ ____ = ____

3.

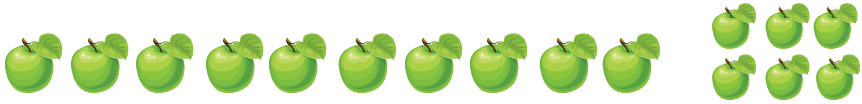

Ben picks 10 apples in the morning and 6 apples in the afternoon. How many apples did he pick altogether?/ Bene kuna toghora apura 10 ngurangura ntani apura 6 pametaha. Apura ngashi ana toghora nadintje kumwe?

____ + ____ = ____

4.

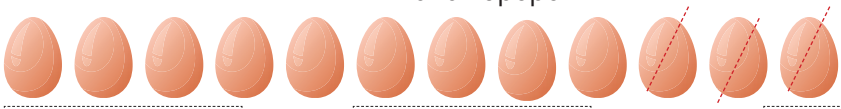

Tom has 12 eggs. He cooks and eats 3 eggs. How many eggs does he have left? / Tom ana kara namaghuta 12. Ghuye ana terekepo maghuta 3. Maghuta mangashi ana hupopo?

____ - ____ = ____

5.

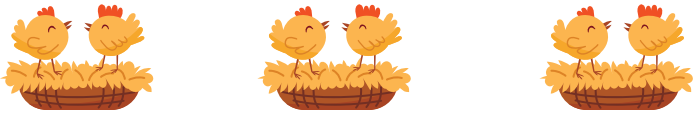

There are 3 nests in a tree. In each nest are 2 chicks. How many chicks are there altogether? / Kushitondo kuna kara vitunguru 3. Mushitunguru shimwe kuna karamo vidira 2. Vidira vingashi navintje kuvipakerera?

____ + ____ + ____ = ____

Copyright © Ministry of Education, Arts and Culture.
All rights reserved. No part of this specific publication may be reproduced without prior permission.

Capital letters and full stops. / Ndanda dadinene navitwa.

5

English rules:

1. We use capital letters for the following:
- a person's name (Alex)
- at the beginning of a sentence (This is my cat.)
- for the word I (I am happy.)
- for the days of the week (It is Monday.)
- for the months of the year (We are in July.)
- for the names of places (I live in Windhoek.)

2. We use a full stop at the end of a sentence.

Veta daRumanyo:

1. Atwe kuruwanita ndanda dadinene ku:
- Lidina lyamuntu (Vishoni)
- Kwakuvarekera ntanto (Ame kwakara nambishi.)
- Mayuva ghamushivike Namuntji ne Mandaha.
- Mwedi damumwaka (Atwe kuna kara mumwedi waNkurupemba.)
- Madina ghamavango. (Ame kwatunga muVinduka

2. Atwe kutura shitwa kughuhura wantanto

Re-write the sentences using capital letters and full stops. / Tjangurura ntanto dino mukutura ko ndanda dadinene navitwa.

1. my name is ben / lidina lyande ne bene

_____

2. i live in windhoek / ame kwatunga muvinduka

_____

3. i am going to the movies on friday / ame ngani kakengera shidanaghuka pativi muutano

_____

4. there is a butterfly on the flower / mambimbidi ko kumucuko

_____

Copyright © Ministry of Education, Arts and Culture.
All rights reserved. No part of this specific publication may be reproduced without prior permission.

Length / Unaure

5

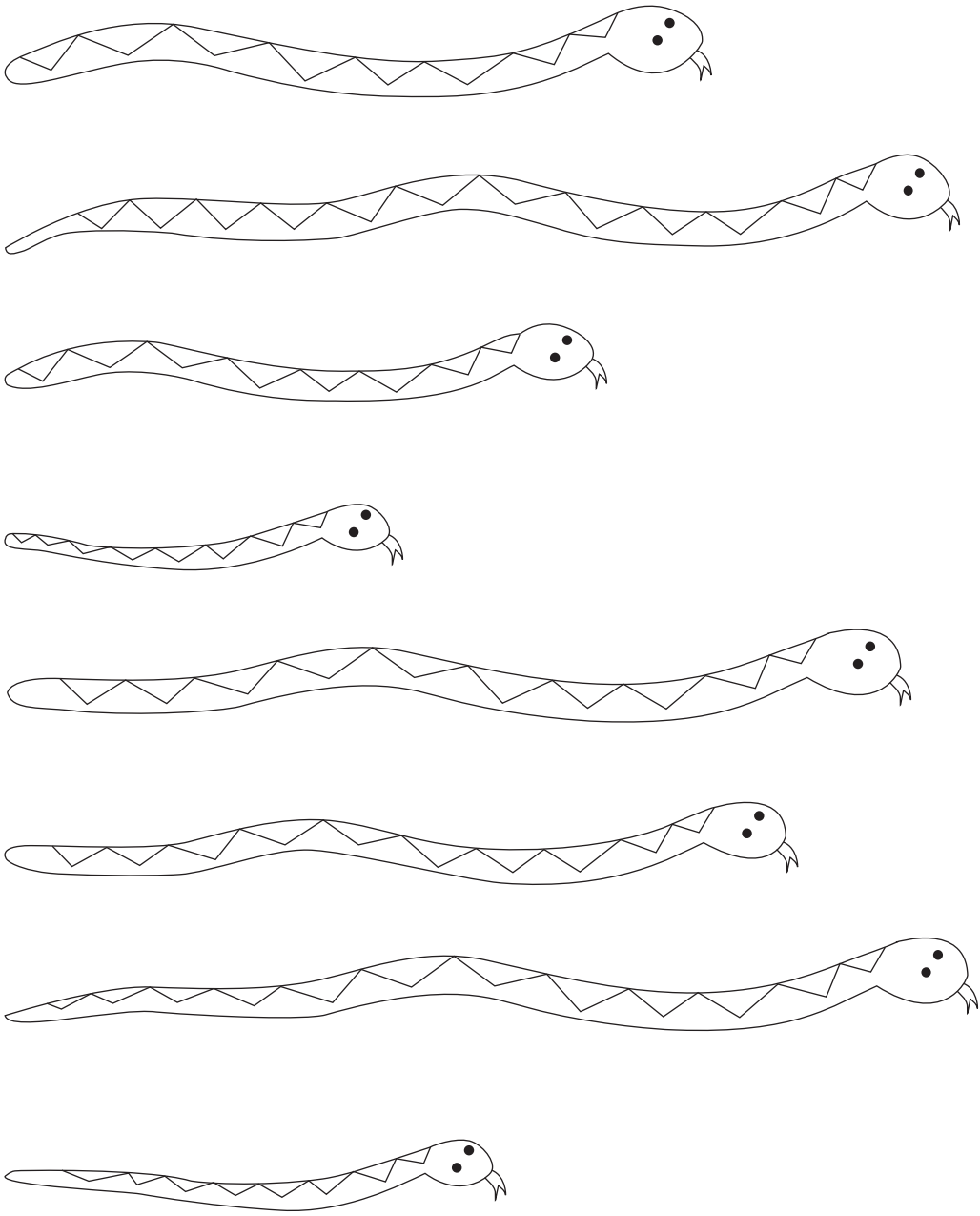

Cut and paste in order by length. Paste from the shortest to the longest. /
Tenga nakurameka kutwara mulikukwamo lyaghunaghure wamayoka.
Rameka kuvarekera liyoka lyalifupi dogoro lyalire.

Copyright © Ministry of Education, Arts and Culture.
All rights reserved. No part of this specific publication may be reproduced without prior permission.

Ministry of Education,
Arts and Culture

NAMIBIAN
COMMUNITY TRUST

Copyright © Ministry of Education, Arts and Culture.
All rights reserved. No part of this specific publication may be reproduced without prior permission.

ONLINE SCHOOL

Shivike 24

English / Rumanyo

1

Reading comprehension / Kuvarura nalikwatoghano

Read the story and answer the questions. / Varura shitimwitira nakulimburura mapuro.

Tom has a dog named Rex. On Monday, Tom left the gate open and Rex got out. He was lost. Tom looked for Rex at the park, but he was not there. Then he looked for him by the lake, but Rex was not there. Tom found Rex at the apple trees. Tom hugged Rex when he found him.

Tame kwakara nambwa yalidina Shingomba. MuMandaha, Tame kapi aghalire kuheka makura Shingomba arupuka pantje. Shingomba akombana. Tame ashanashana Shingomba kwakudanaghukira ene ngoli kapi amuwanine. Ayendi nka akamushane kulikora, ene ngoli nako kapi akamuwanineko. Tame akamuwana Shingomba kuvitondo vyaapura. Tame adamuna nakumamatera Shingomba.

1. When does this story take place? / Ruvede munke shashorokire shitimwitira shino?

_____

2. What happened on Monday? / Vinke vyashorokiro muMandaha?

_____

3. Where was the first place Tom looked for Rex? / Kulivango munke lyakuhova aka shanine Tame Shingombe?

_____

4. Where did Tom find Rex? / Kuni akawanine Tame Shingomba?

_____

5. What would you do if you lost your dog? / Vinke ngaghuruwana ntjene ngaghukombanita mbwa yoye?

_____

Copyright © Ministry of Education, Arts and Culture.
All rights reserved. No part of this specific publication may be reproduced without prior permission.

Numbers / Nomora

1

Counting forward and backwards in tens. /
Vara kutwara kumeho nakangaranyima mumurongo.

32, 42, 52, _____, _____, _____, _____, _____

91, 81, _____, 61, _____, _____, _____, _____

11, 21, _____, _____, 51, _____, _____, _____

87, 77, _____, 57, _____, _____, _____, _____

79, 69, _____, _____, 39, _____, _____, _____

Round off to the nearest 10. / Ghongora pepi na 10.

34 = _____ 27 = _____ 18= _____

41 = _____ 29 = _____ 14 = _____

Arrange the numbers from small to big. / Tjanga nomora mulikukwamo kuvarekera kunomoradidi dogoro nomoranene.

54 91 73 33 48 _____

27 87 19 43 37 _____

29 17 26 37 41 _____

74 39 26 65 45 _____

18 61 81 16 6 _____

NAMIBIAN COMMUNITY TRUST

Copyright © Ministry of Education, Arts and Culture.
All rights reserved. No part of this specific publication may be reproduced without prior permission.

ONLINE SCHOOL

1

English Activity

Number names

Unscramble the number names.

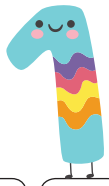

n o e

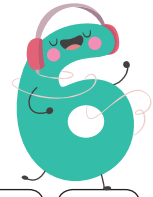

s i x

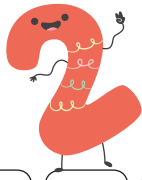

o t w

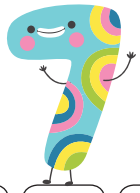

s e v n e

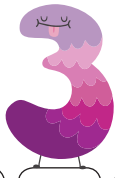

e t e r h

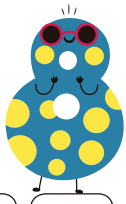

h e g t i

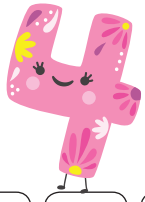

u r f o

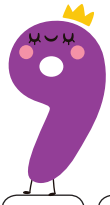

e i n n

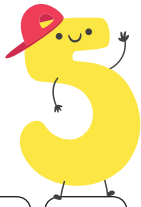

e f v i

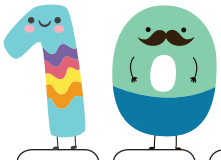

e n t

Shivike 24

Ntambondunge 1

Ministry of Education, Arts and Culture

Capricorn Foundation

Copyright © Ministry of Education, Arts and Culture.
All rights reserved. No part of this specific publication may be reproduced without prior permission.

My Zone ONLINE SCHOOL

Vocabulary/ Ghushwinkango

2

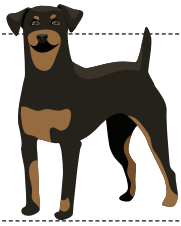

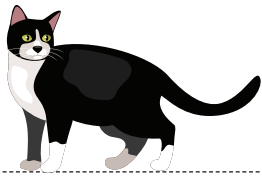

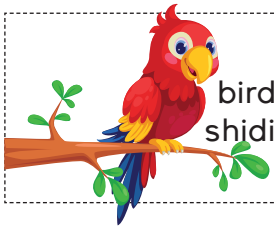

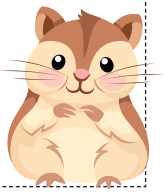

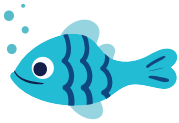

Read the vocabulary words. /
Varura ghushwinkango:

dog/
mbwa

cat/
mbishi

bird /
shidira

pet /
mpuku

fish/ ntjwi

Fill in the missing letters:

d ___ g

b ___ rd

c ___ t

p___ t

f___ sh

Yudapo ndanda dina piropo:

Mb___ a

Sh ___ d___ r___

Mb___ sh___

Nt ___ w___

Search the vocabulary words.

f	i	s	h	o
c	s	p	e	t
a	p	r	u	l
t	b	i	r	d
d	o	g	k	n

Shana ghushwinkango mushimbangu.

m	b	i	s	h	i	N	w	e	p	o
i	g	l	v	o	t	T	a	M	e	t
m	p	u	k	u	e	J	p	B	s	l
t	r	o	e	t	e	w	d	w	e	r
p	w	s	h	i	d	i	r	a	v	v

Ministry of Education, Arts and Culture

NAMIBIAN COMMUNITY TRUST

Copyright © Ministry of Education, Arts and Culture.
All rights reserved. No part of this specific publication may be reproduced without prior permission.

ONLINE SCHOOL

Sight words / Nkangomonayiko

2

Read: yellow here away

Trace it:

yellow

here

Write it:

Find and circle the sight words.

jump
here see yellow
where help play

Read each sentence.
Circle the sight words.

1. The sun is yellow.
2. You can play here.
3. The dog ran away.

Varura: Shinalihenga okuno kayende

Dekera:

shinalihenga

okuno

Tjanga:

Shana nakudingilika nkangomonayiko.

okuno kumona kuvatuka
kuvatera shinalihenga
kuninko kudanaghuka

Varura ntanto.
Dingilikamo nkangomonayiko

1. Liyuva ne lyashinalihenga.
2. Kuvura ghudanaghukire okuno.
3. Mbwa yinaduka yikayende.

Choose two sight words and write your own sentences. / Toghororapo nkangomonayiko mbiri ghutjange ntanto danaghumoye.

Copyright © Ministry of Education, Arts and Culture.
All rights reserved. No part of this specific publication may be reproduced without prior permission.

10 More 10 Less / Yingi na 10 ntani yisheshu na 10

2

Write the numbers that are 10 more and 10 less for each popsicle. Color the popsicles. / Yingipita na 10 ntani sheshupita na 10 nomora oyo vanakupa.

32 10 more Yingi na 10 ..... 10 less Yisheshu na 10	12 10 more Yingi na 10 ..... 10 less Yisheshu na 10 .....
51 10 more Yingi na 10 ..... 10 less Yisheshu na 10	66 10 more Yingi na 10 ..... 10 less Yisheshu na 10 .....
24 10 more Yingi na 10 ..... 10 less Yisheshu na 10	11 10 more Yingi na 10 ..... 10 less Yisheshu na 10 .....
90 10 more Yingi na 10 ..... 10 less Yisheshu na 10	84 10 more Yingi na 10 ..... 10 less Yisheshu na 10 .....
47 10 more Yingi na 10 ..... 10 less Yisheshu na 10	82 10 more Yingi na 10 ..... 10 less Yisheshu na 10 .....

Copyright © Ministry of Education, Arts and Culture.
All rights reserved. No part of this specific publication may be reproduced without prior permission.

3

English Activity

Phonics

Trace

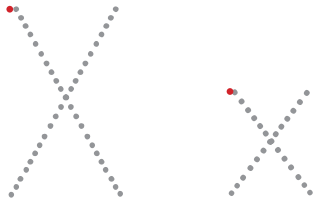

Draw a line from the circle to the images that begin with the letter 'x':

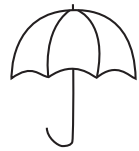

umbrella

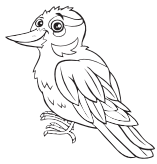

xenops

X x

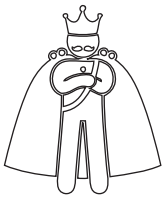

king

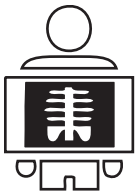

x-ray

Circle the x's in the sentence:

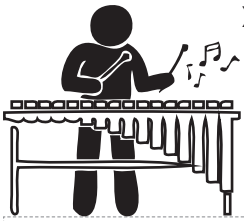

Xavier plays with his toy ox and xylophone.

Trace

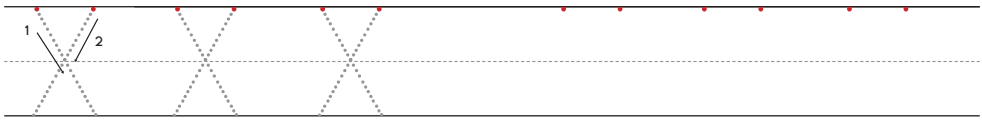

Write

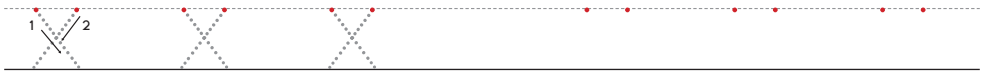

Colour the picture that start with the letter 'x'

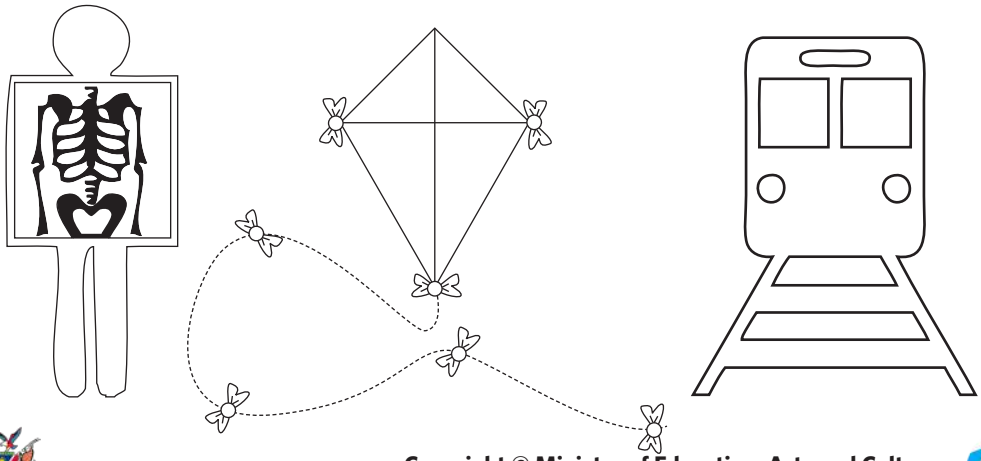

Shivike 24

Ntambondunge 1

Copyright © Ministry of Education, Arts and Culture.
All rights reserved. No part of this specific publication may be reproduced without prior permission.

Capacity / Ukalimo

3

More vs Less / Ghungi kushetakanita naghusheshu

Circle the one with more water. / Dingilika nkinda yinakaro namema ghamangi.

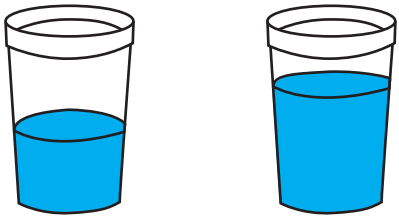

Circle the one with less water. / Dingilika nkinda yamema ghamasheshu.

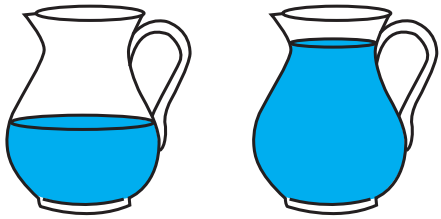

Circle the one with less water. / Dingilika likende lyamema ghamasheshu.

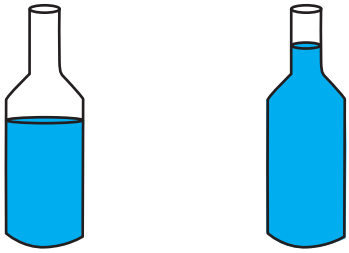

Circle the one with more water. / Dingilika nkinda yamema ghamasheshu.

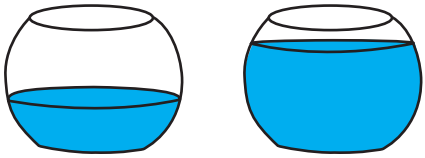

Circle the one with less water. / Dingilika nkinda yamema ghamasheshu

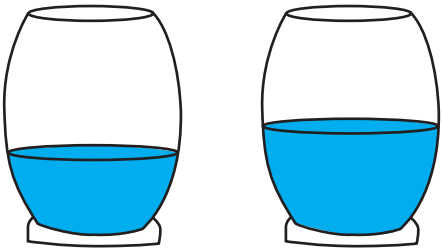

Circle the one that has more water. / Dingilika nkinda yinakaro namema ghamangi.

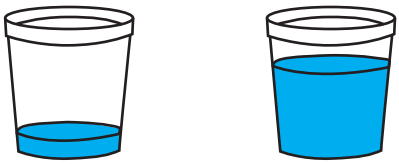

Ntambondunge 1

Shivike 24

Ministry of Education, Arts and Culture

NAMIBIAN COMMUNITY TRUST

Copyright © Ministry of Education, Arts and Culture.
All rights reserved. No part of this specific publication may be reproduced without prior permission.

ONLINE SCHOOL

Geometry / Vishwishongofanikito

3

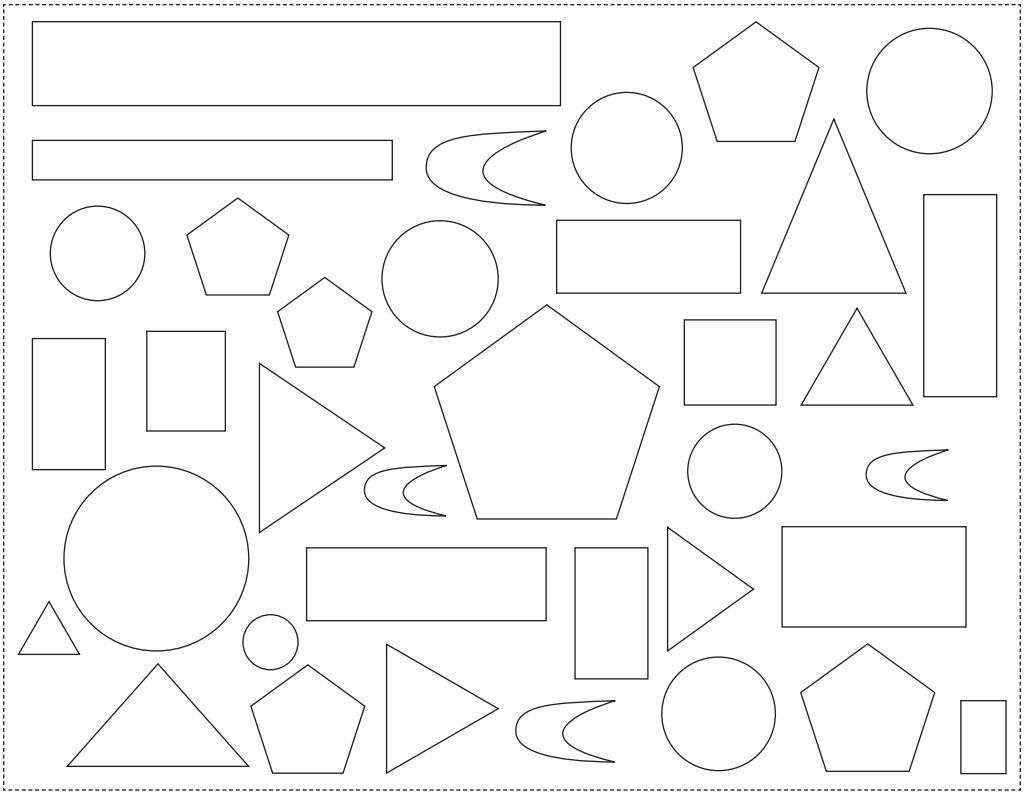

Colour all the triangles green. / Kwita ndombwe yashinamahako vikovhutatu navintje.

How many triangles are there? / Vikovhutatu vingashi po?

Colour all the squares red. / Kwita ndombwe yayigeha vikwambando navintje.

How many squares are there?/ Vikwambando vingashi po?

Colour all the rectangles blue. / Kwita ndombwe yashinaliwiru vikovhune navintje.

How many rectangles are there? / Vikovhune vingashi po?

Copyright © Ministry of Education, Arts and Culture.
All rights reserved. No part of this specific publication may be reproduced without prior permission.

Syllables / Dimushagharo

4

Look at the pictures. Say the word, clap out the syllables and colour the right number. / Kenga kumafano. Varura nkango, kanda kutwara kudimushagharo nakukwita nomora yaghuhunga.

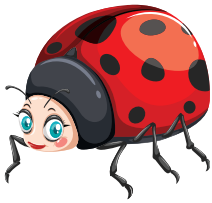

ladybug

shimbumburu

1 2 3 3

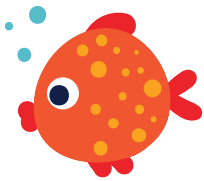

fish

ntjwi

1 2 3

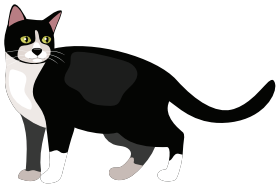

cat

mbishi

1 2 3

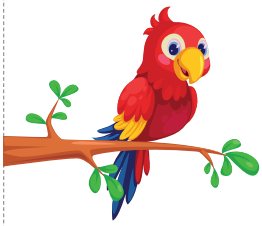

parrot

liporo

1 2 3

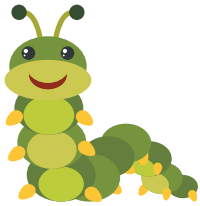

caterpillar

lighungu

1 2 3

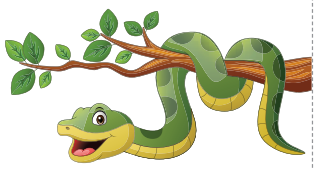

snake

liyoka

1 2 3

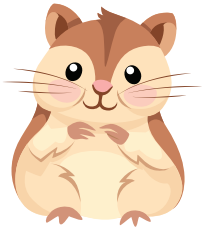

hamster

mpuku

1 2 3

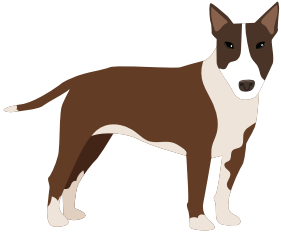

dog

mbwa

1 2 3

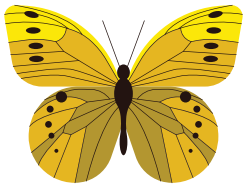

butterfly

limbimbidi

1 2 3 3

Ntambondunge 1

Shivike 24

Copyright © Ministry of Education, Arts and Culture.
All rights reserved. No part of this specific publication may be reproduced without prior permission.

English

Simple Present Tense : Verb to be

Fill in: am, is, are.

1. We _____ scared.

2. He _____ in the garden.

3. I _____ drawing shapes.

4. They _____ riding their bicycles.

5. She _____ a nurse.

6. You _____ a smart boy.

7. I _____ sleepy.

8. The girls _____ hungry.

9. Tom and I _____ scientists.

10. It _____ sad.

Copyright © Ministry of Education, Arts and Culture.
All rights reserved. No part of this specific publication may be reproduced without prior permission.

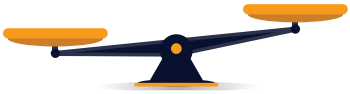

English Activity

Mass

Heavier / lighter with a balance scale.

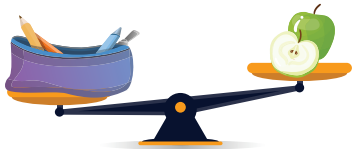

Look at the following scales and fill in the blanks with heavier than, lighter than or the same as.

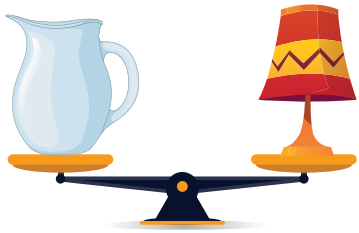

The pencil case weighs

_____ the apple.

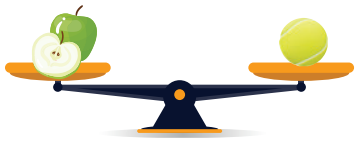

The pitcher weighs

_____ the lamp.

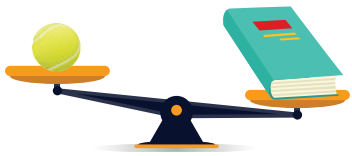

The tennis ball weighs

_____ the apple.

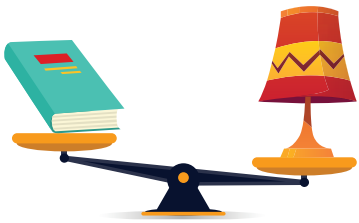

The tennis ball weighs

_____ the book.

The lamp weighs

_____ the book.

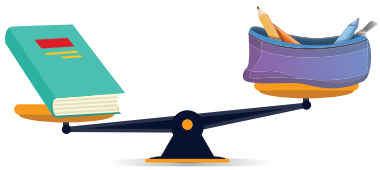

The pencil case weighs

_____ the book.

Ntambondunge 1

Shivike 24

Ministry of Education, Arts and Culture

NAMIBIAN COMMUNITY TRUST

Copyright © Ministry of Education, Arts and Culture.
All rights reserved. No part of this specific publication may be reproduced without prior permission.

ONLINE SCHOOL

I LOVE MY PETS

English Activity

5

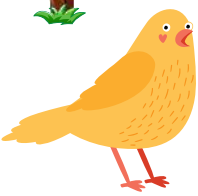

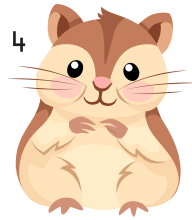

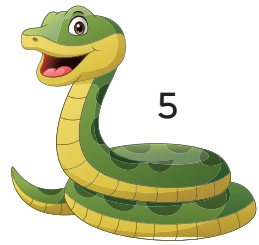

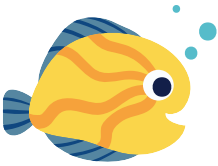

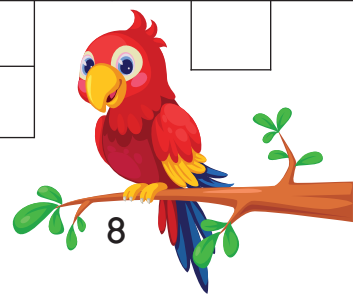

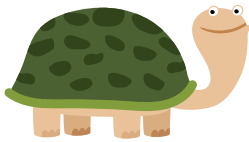

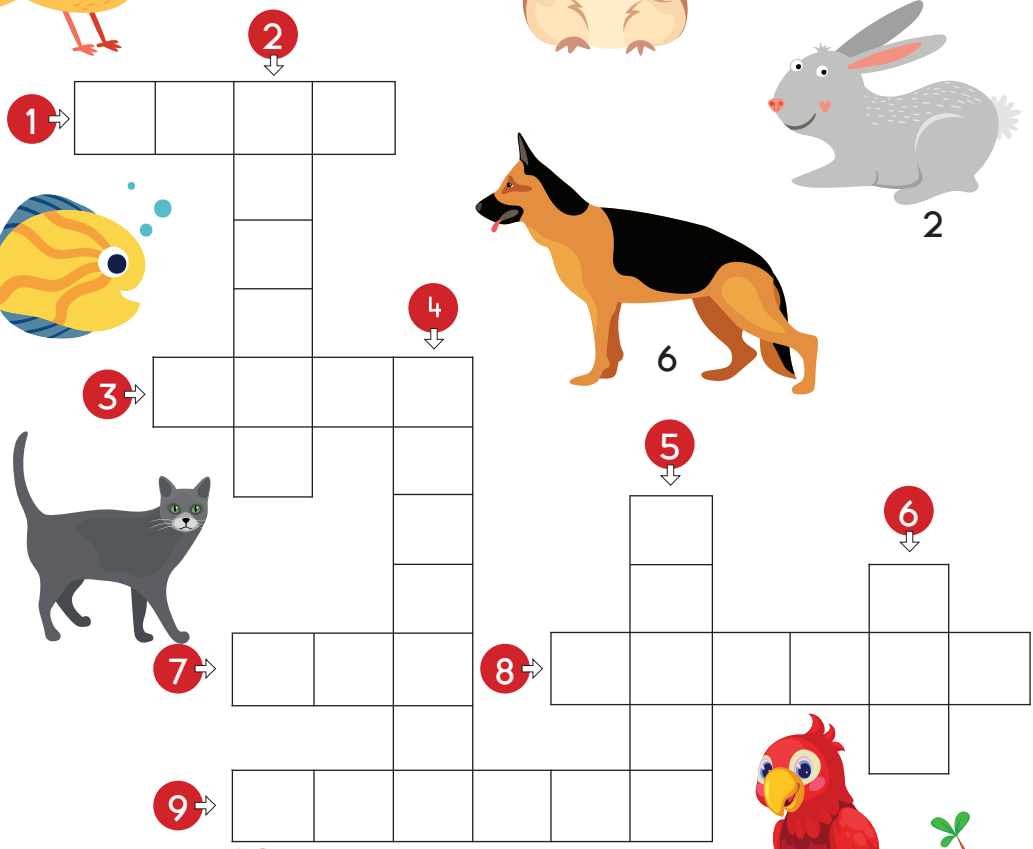

Crossword puzzle

dog cat turtle rabbit hamster

snake parrot bird fish

Shivike 24

Ntambondunge 1

Ministry of Education, Arts and Culture

Capricorn Foundation

Copyright © Ministry of Education, Arts and Culture.
All rights reserved. No part of this specific publication may be reproduced without prior permission.

My Zone ONLINE SCHOOL

Data Handling / Garafika

5

Study the picture graph. Use the information from the graph to answer the questions below. / Kenga kugarafika yamafano ghuruwanite mapukururo mukulimburura mapuro kuntji.

Pets in Thea's Pet shop / Vikorama vyakuweka mumundi

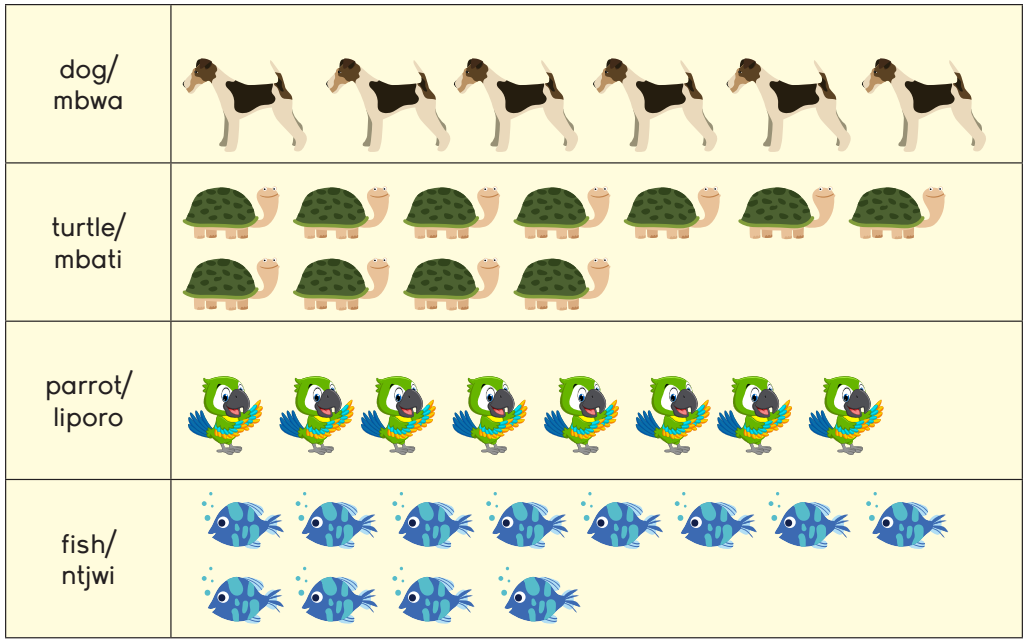

1. How many of each? / Ntjanga ghungi wakehe vikorama?

dog/mbwa	parrot/liporo	turtle/mbati	fish/ntjwi

2. Are there more turtles than dogs? / Vambati vangi kupitakana mbwa ndi? .....

3. Which pet animals count to 8? / Vikorama munke vinakaro 8? .....

4. What is the total number of pets in the shop? / vikorama vingashi navintje kuvipakerera ?

.....

Ministry of Education, Arts and Culture

NAMIBIAN COMMUNITY TRUST

Copyright © Ministry of Education, Arts and Culture.
All rights reserved. No part of this specific publication may be reproduced without prior permission.

ONLINE SCHOOL

Success begins with education

Parents will be able to visit the website and watch daily videos or they can subscribe to our Zoshy Telegram channel to receive daily videos. One can also download the PDF version of the book on the website. Also watch our daily show on Active Kids to watch your favourite lessons.

ONLINE

https://t.me/zoshyonline

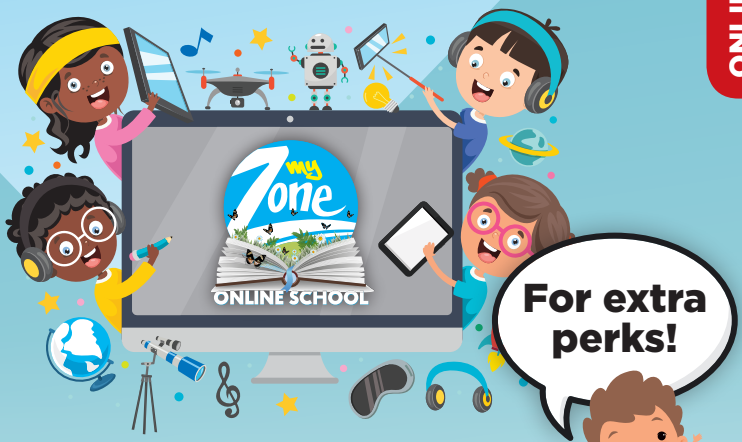

How does it work?

Register at zoshy

You can save your favourite lessons and find them easier

Easy peasy steps to follow

Step 1: Find us at www.zoshy.online or scan the QR code
Step 2: Find your grade and select the year
Step 3: Choose your language
Step 4: Choose the week you want to learn out of
Step 5: Choose lessons from what lessons there are
Step 6: Download booklet if you do not have it
Step 7: Watch and follow the teacher as she explains what to do in the book
Step 8: Follow us on Facebook (Zoshy & Active Kids) to never miss a video
Step 9: Subscribe to our Zoshy Telegram channel if you want to recieve daily updates

www.zoshy.online

In collaboration with the Ministry of Education, Arts and Culture

PRINT

1

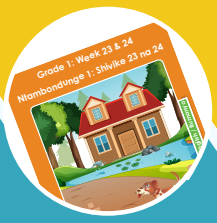

Turn the booklet to landscape.

2

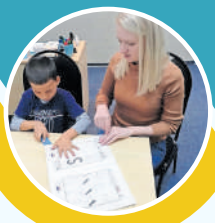

Take a ruler & tear the booklet at the top long fold.

3

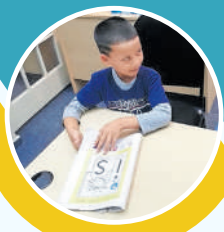

Fold the booklet in half.

4

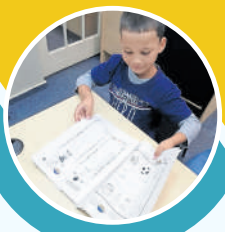

The learning journey can start.

STEPS
HOW TO TEAR & USE THE BOOKLET

Ministry of Education Arts and Culture

NAMIBIAN COMMUNITY TRUST

Capricorn Foundation

ONLINE SCHOOL

ACTIVE KIDS

VATERA MUKUKENITA GHUDJUNI

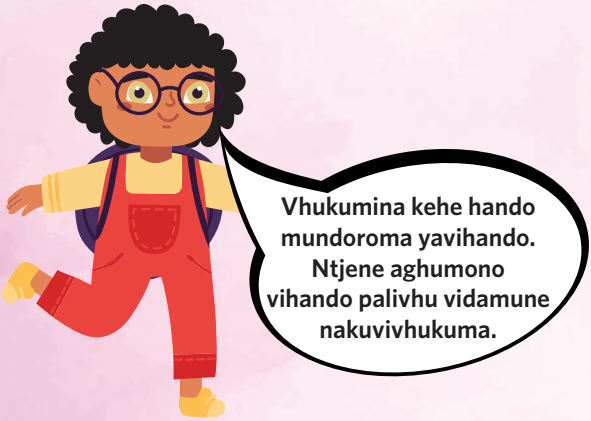

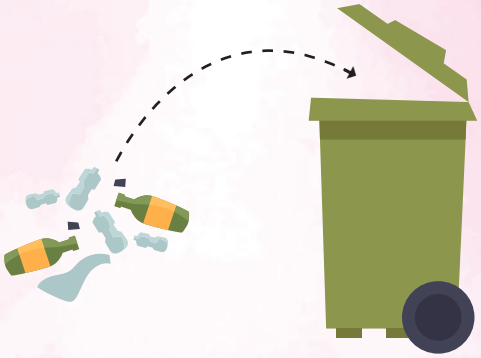

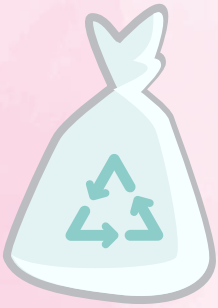

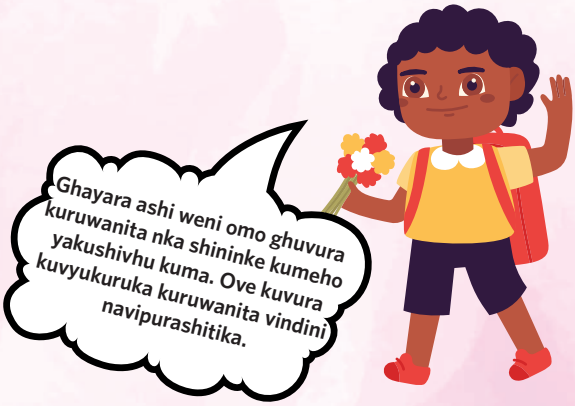

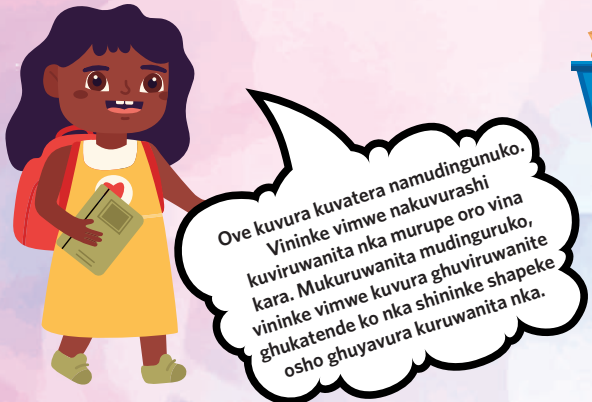

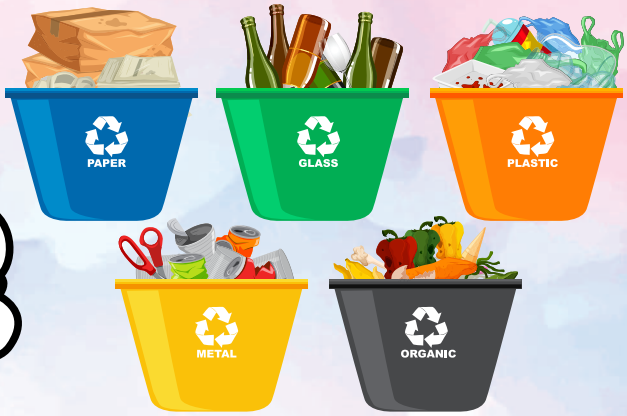